Name : _____

Addition and Subtraction

Within 10: S3

1) 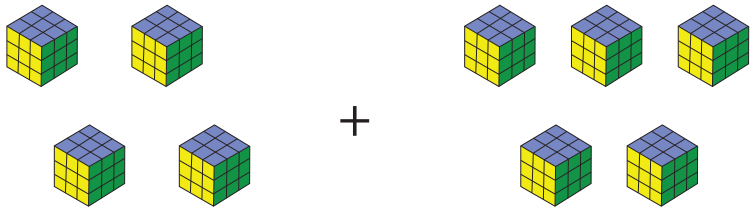 + = ☐

2) 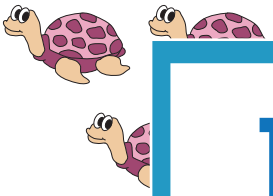 = ☐

3) 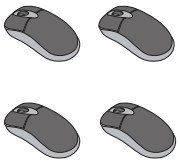 = ☐

4) 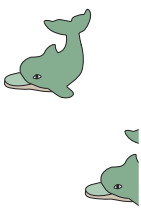 = ☐

5) 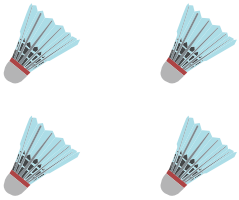 + 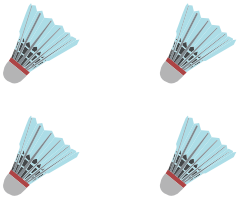 = ☐

PREVIEW

Gain complete access to the largest collection of worksheets in all subjects!

Members, please log in to download this worksheet.

Not a member? Please sign up to gain complete access.

www.mathworksheets4kids.com