Name : _____

Addition and Subtraction

Within 5: S3

Count the pictures in each set and write the addition or subtraction sentence.

1) 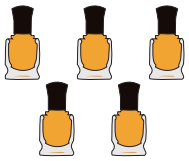 – 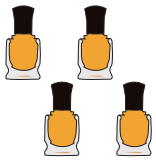

_____ – = _____

2) 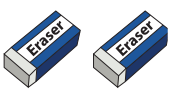

_____ = _____

3) 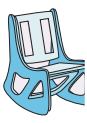

_____ = _____

4) 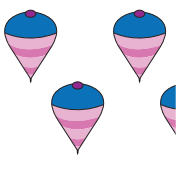

_____ – _____ = _____

5) 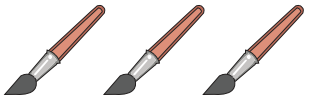 + 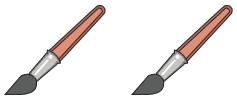

_____ + _____ = _____

PREVIEW

Gain complete access to the largest collection of worksheets in all subjects!

Members, please log in to download this worksheet.

Not a member? Please sign up to gain complete access.

www.mathworksheets4kids.com