Name: _____

Making 10

Sheet 1

Draw more shapes to make 10 and complete the addition equation.

1)

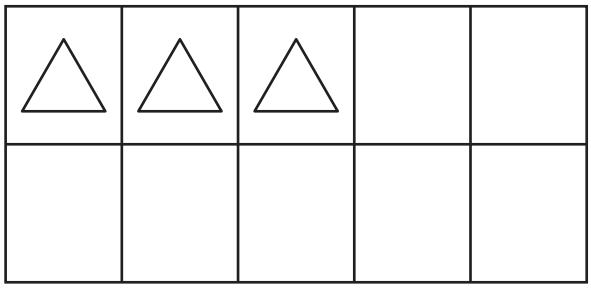

3 + ____ = 10

2)

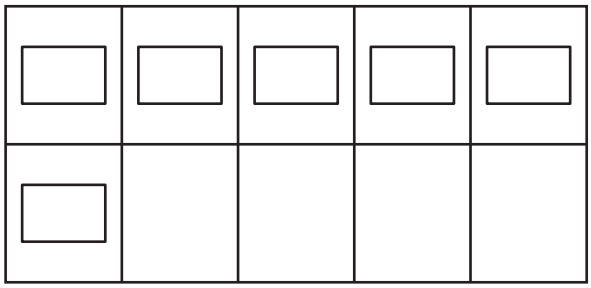

6 + ____ = 10

3)

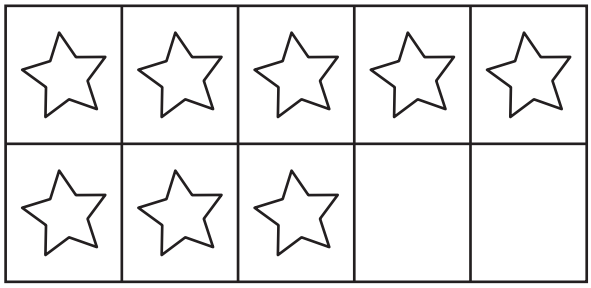

8 + ____ = 10

4)

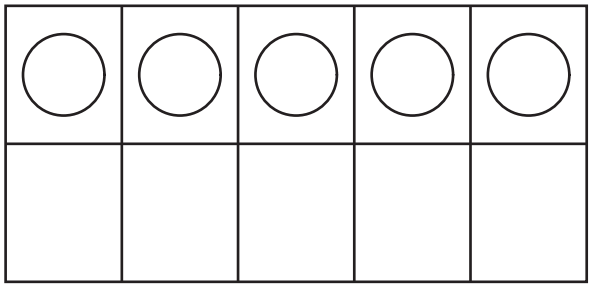

5 + ____ = 10

5)

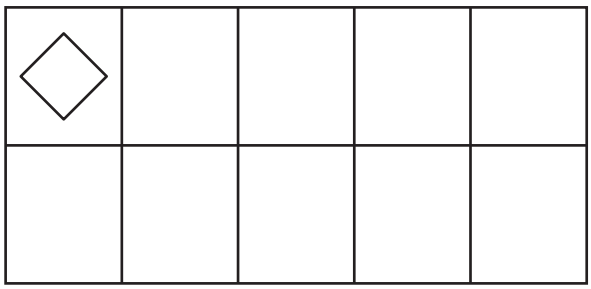

1 + ____ = 10

6)

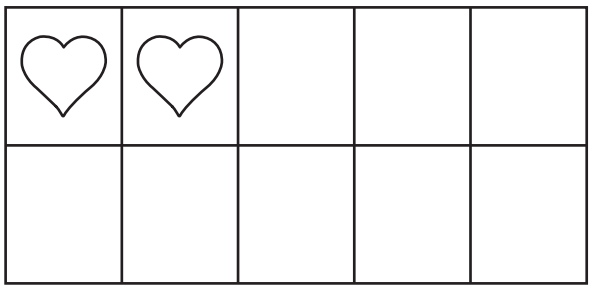

2 + ____ = 10