Student Name: _____ **Score:**

Missing Number Bond

Single digit: M

Use addition or subtraction to find the missing numbers:

1) 11 ( ) 6

2) ( ) 3 9

3) ( ) 8 ( ) 6

5) ( ) 4 ( ) ( )

7) ( ) ( ) ( ) 8

9) 13 9 ( )

10) 15 ( ) 8

PREVIEW

Gain complete access to the largest collection of worksheets in all subjects!

Members, please log in to download this worksheet.

Not a member? Please sign up to gain complete access.

www.mathworksheets4kids.com

Student Name: _____ Score:

Answer key

Missing Number Bond

Single digit: M

1) 11 — 5, 6

2) 12 — 3, 9

3) 8, 6

5) 4, 5

7) 6, 8

9) 13 — 9, 4

10) 15 — 7, 8

PREVIEW

Gain complete access to the largest collection of worksheets in all subjects!

Members, please log in to download this worksheet.

Not a member? Please sign up to gain complete access.

www.mathworksheets4kids.com