Name : _____ Score : _____

Count & Add

Sums up to 20: S2

1)

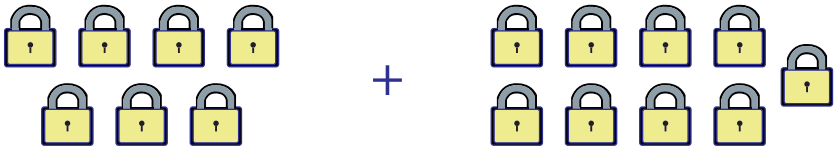

7 + 9 = ☐

2)

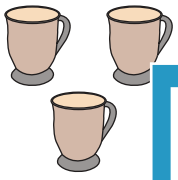

4 = ☐

3)

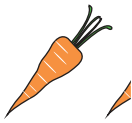

2 = ☐

4)

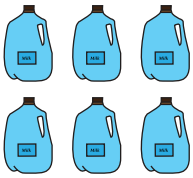

10 = ☐

5)

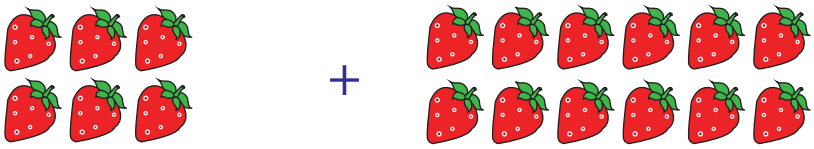

6 + 12 = ☐

PREVIEW

Gain complete access to the largest collection of worksheets in all subjects!

Members, please log in to download this worksheet.

Not a member? Please sign up to gain complete access.

www.mathworksheets4kids.com