Name : _____ Score : _____

Base Ten Blocks

Sheet 3

1)

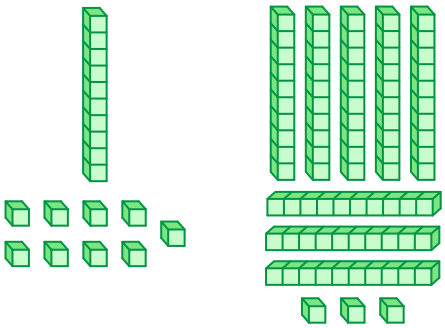

☐ + ☐ = ☐

2)

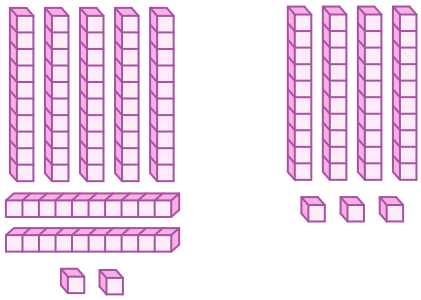

☐ + ☐ = ☐

3)

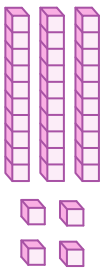

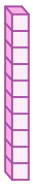

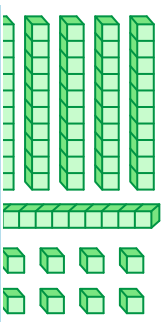

☐ + ☐ = ☐

5)

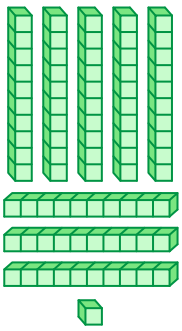

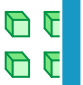

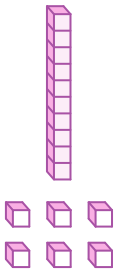

☐ + ☐ = ☐

7)

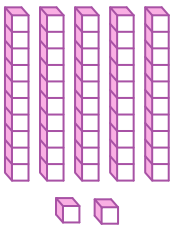

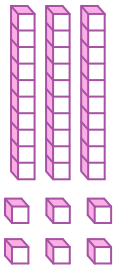

☐ + ☐ = ☐

8)

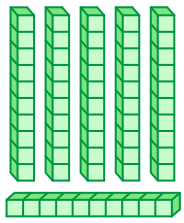

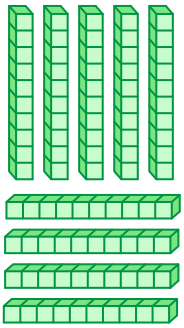

☐ + ☐ = ☐

PREVIEW

Gain complete access to the largest collection of worksheets in all subjects!

Members, please log in to download this worksheet.

Not a member? Please sign up to gain complete access.

www.mathworksheets4kids.com

Name : _____ Score : _____

Answer Key

Base Ten Blocks

Sheet 3

1)

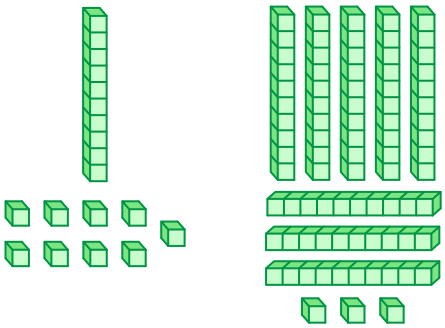

19 + 83 = 102

2)

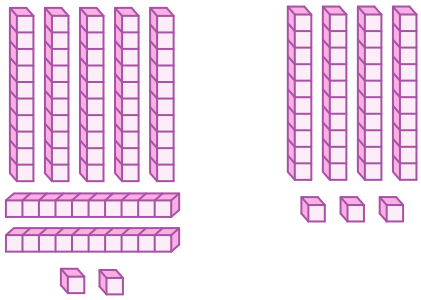

72 + 43 = 115

3)

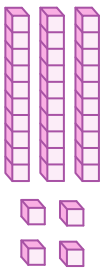

34 + (

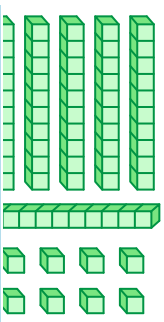

68 = 124

5)

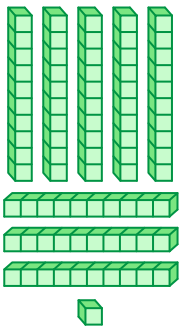

81 + (

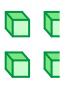

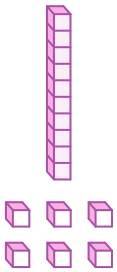

16 = 91

7)

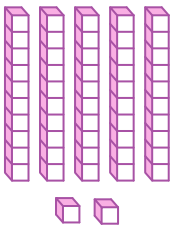

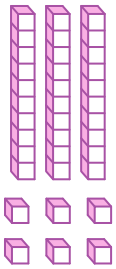

52 + 36 = 88

8)

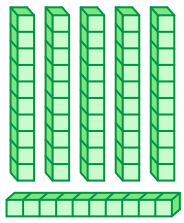

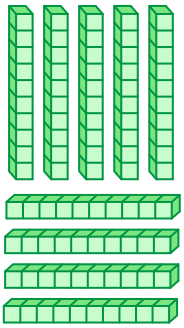

60 + 90 = 150

PREVIEW

Gain complete access to the largest collection of worksheets in all subjects!

Members, please log in to download this worksheet.

Not a member? Please sign up to gain complete access.

www.mathworksheets4kids.com