Name : _____

Types of Angles - Revision

T1S1

A) Identify each angle as acute, right, obtuse, straight, or reflex.

1)

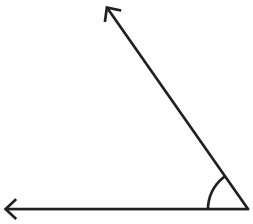

_____

2)

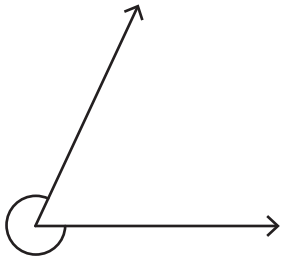

_____

B) 1) Which of the following is a right angle?

a)

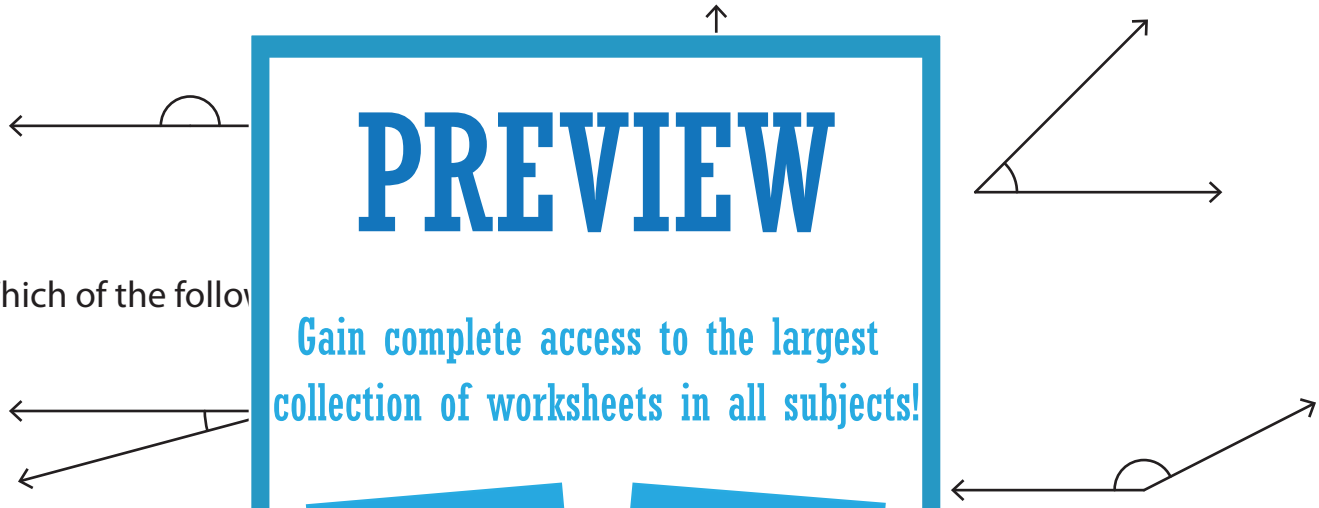

2) Which of the follo

a)

PREVIEW

Gain complete access to the largest collection of worksheets in all subjects!

Members, please log in to download this worksheet.

Not a member? Please sign up to gain complete access.

www.mathworksheets4kids.com

C) Identify the type of ea of angle formed by the ock.

1)

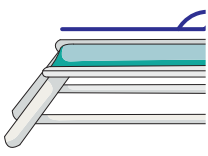

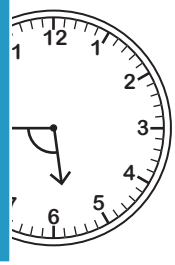

_____

_____

2)

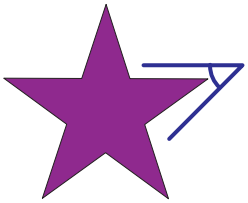

_____

2)

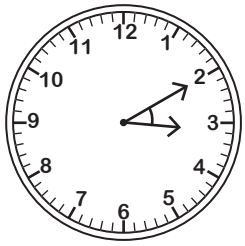

_____