Name : _____

Comparing Area

Sheet 3

= 1 yd²

Find the area of the shapes in each grid. Fill in the box with appropriate symbol <, > or = in each problem.

1)

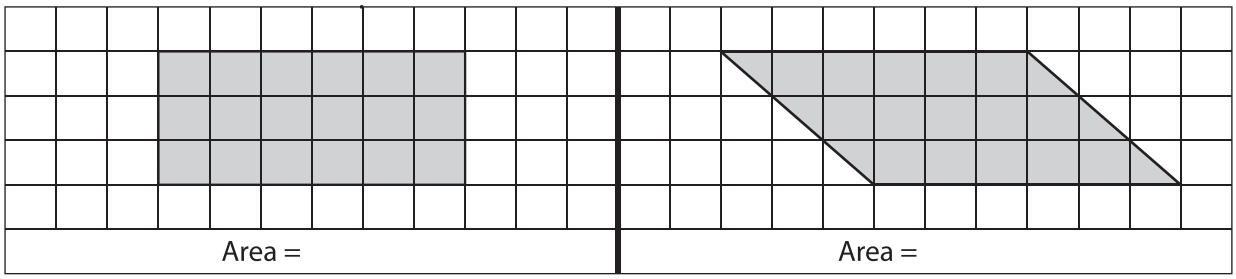

Area of Rectangle ☐ Area of Parallelogram

2)

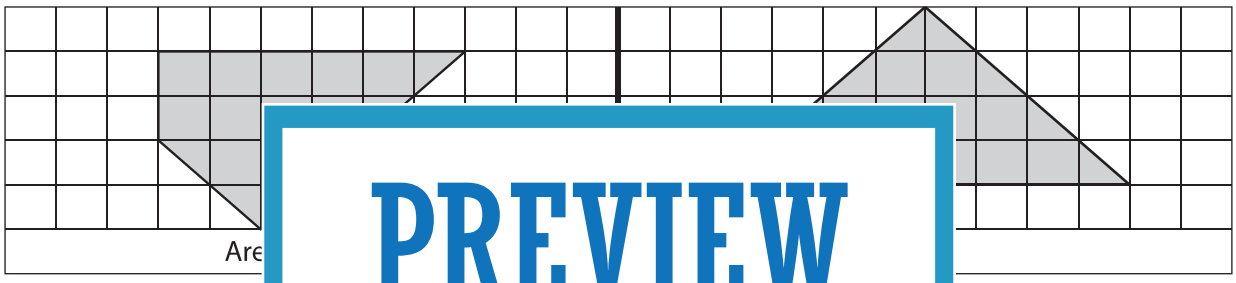

3)

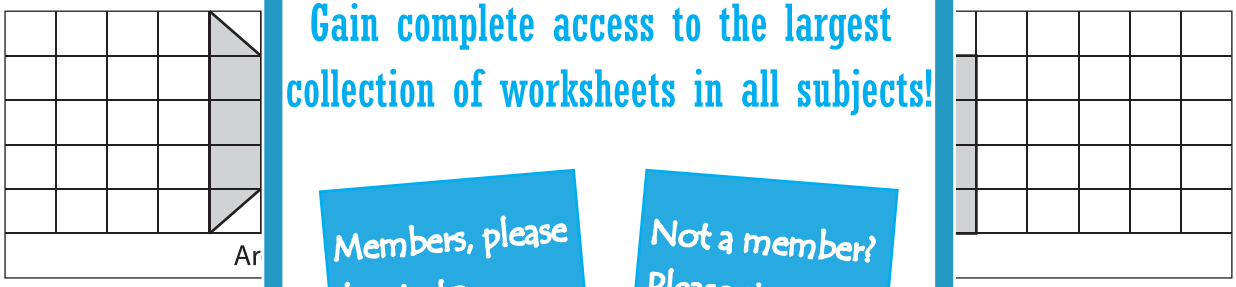

4)

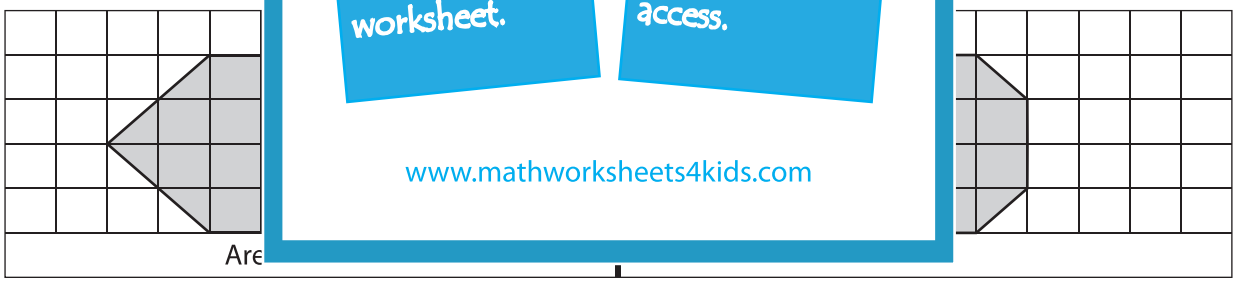

Area of Hexagon ☐ Area of Octagon

5)

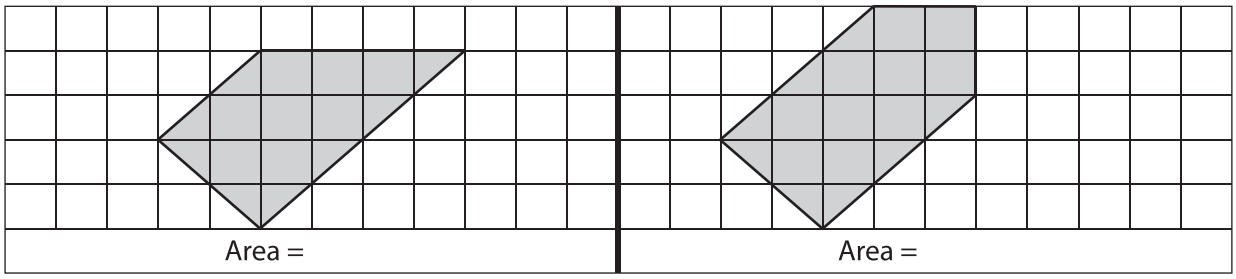

Area of Trapezoid ☐ Area of Pentagon

PREVIEW

Gain complete access to the largest collection of worksheets in all subjects!

Members, please log in to download this worksheet.

Not a member? Please sign up to gain complete access.

www.mathworksheets4kids.com