Name : _____

Drawing Shapes

Sheet 1

= 1 square unit

Draw any shape in each grid with the following area.

1)

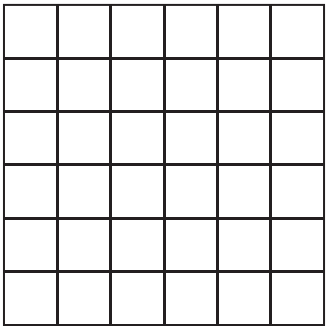

Area = 26 square units

2)

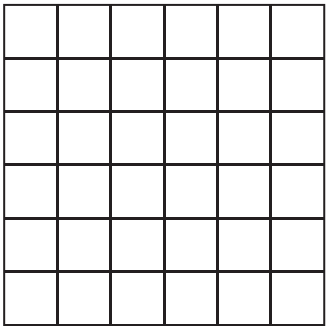

Area = 22 square units

3)

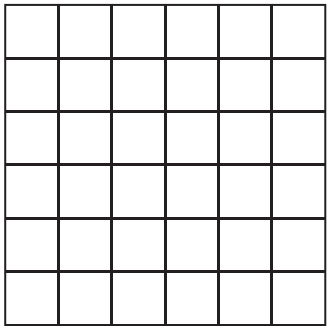

Area = 13 square units

4)

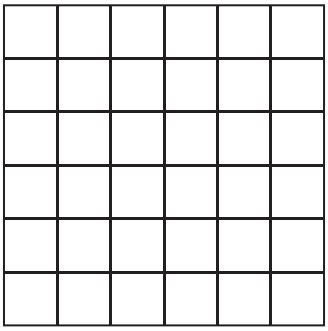

Area = 17 square units

5)

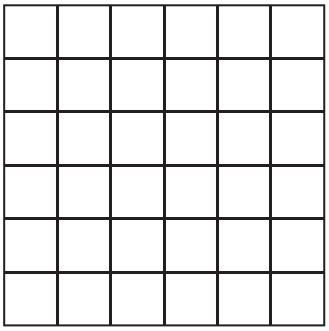

Area = 10 square units

6)

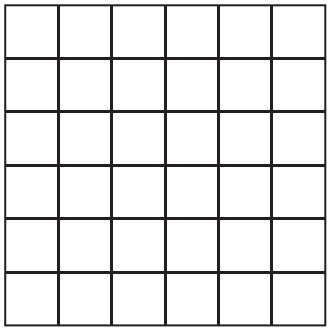

Area = 24 square units

7)

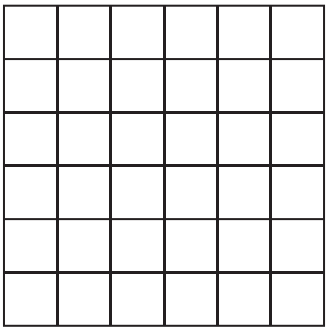

Area = 19 square units

8)

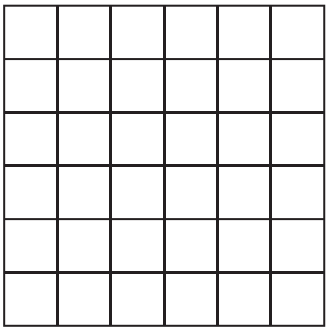

Area = 15 square units

9)

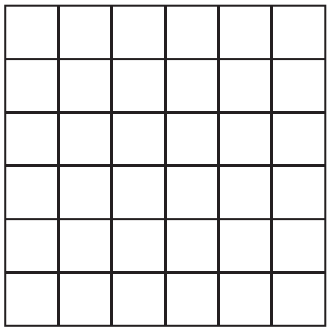

Area = 28 square units

Draw 3 different shapes each with an area of 20 square units.

10)

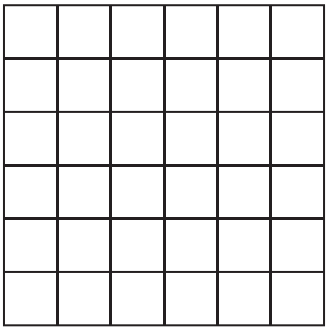

11)

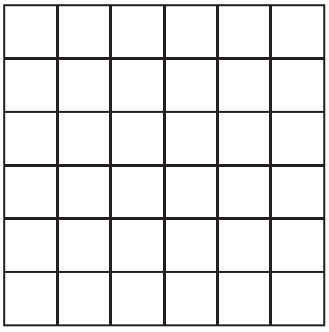

12)

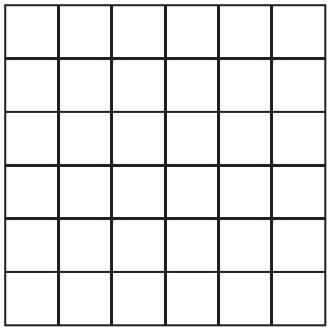