Name : _____

Counting Squares

L2S3

Find the area of each shape.

= 1 square unit

1)

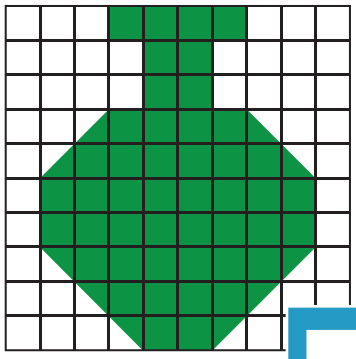

Area = ( ) square units

2)

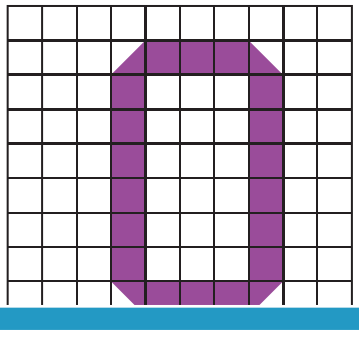

Area = ( ) square units

3)

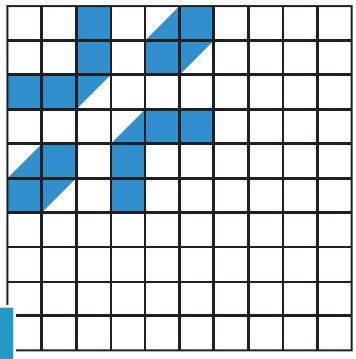

Area = ( ) square units

4)

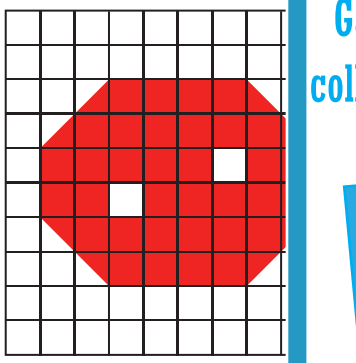

Area = ( ) square units

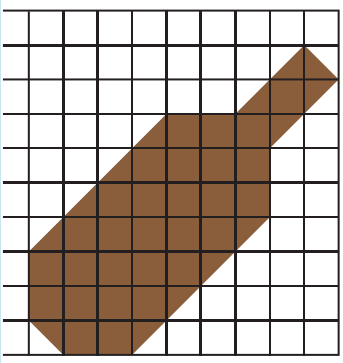

Area = ( ) square units

7)

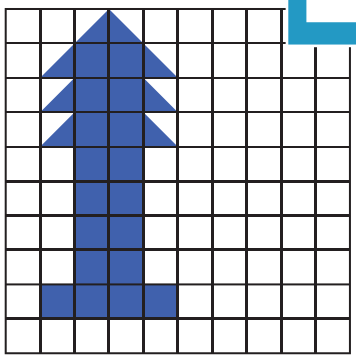

Area = ( ) square units

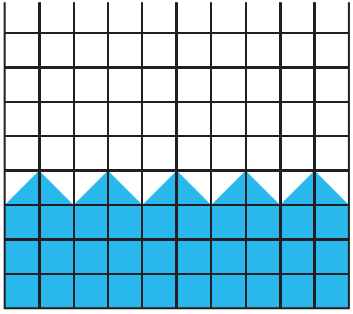

Area = ( ) square units

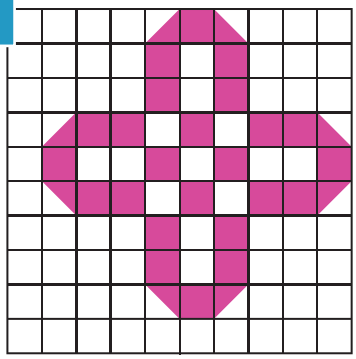

Area = ( ) square units

PREVIEW

Gain complete access to the largest collection of worksheets in all subjects!

Members, please log in to download this worksheet.

Not a member? Please sign up to gain complete access.

www.mathworksheets4kids.com