Name : _____

Sheet 1

# Drawing & Interpreting a Bar Graph

Use the information given in the table to draw a bar graph, and answer the questions.

| | | |
|---|---|---|
| 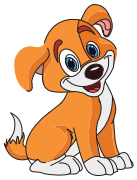 | 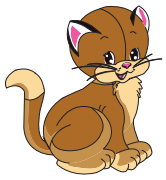 | 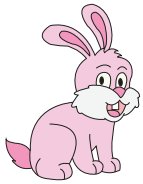 |
| **6** | **8** | **2** |

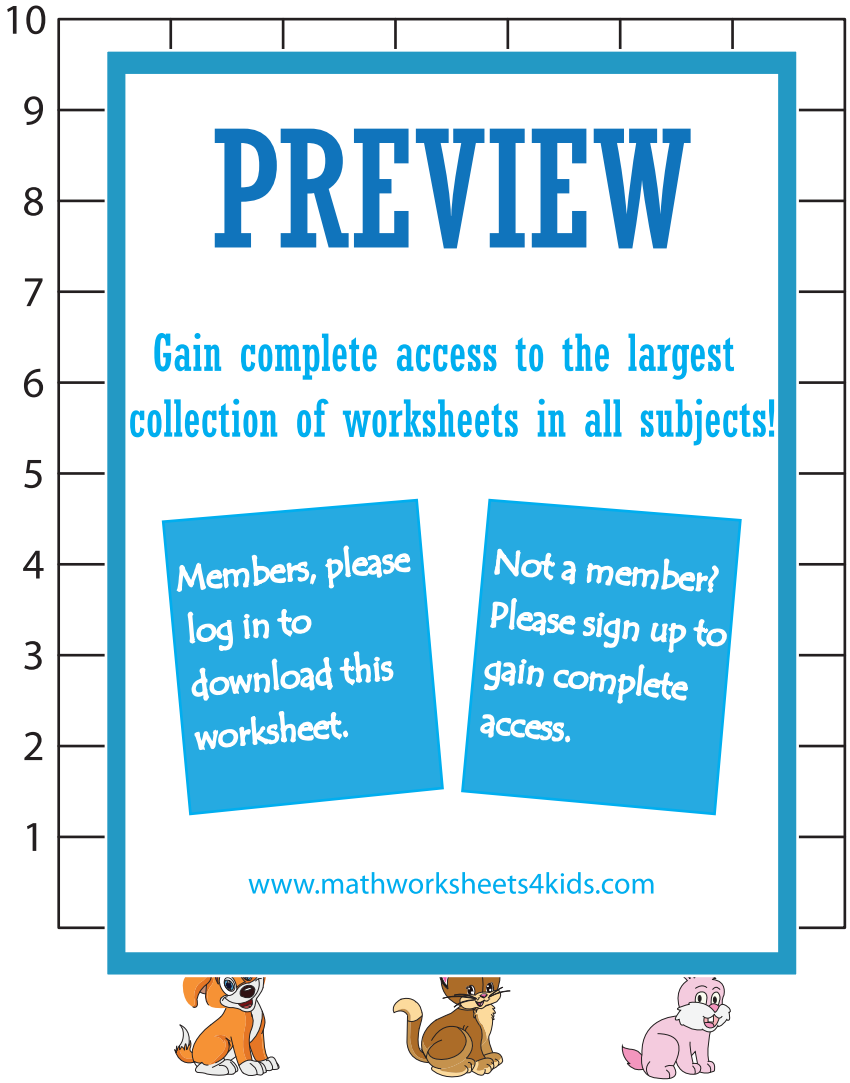


1) How many fewer 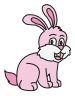 are there than 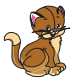 ? _____

2) How many more 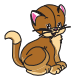 are there than 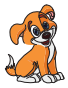 ? _____

3) How many animals are there in all? _____