Name : _____ Score : _____

L2S5

Place Value Blocks - 2 Digits

Write the number formed by base ten blocks.

1)

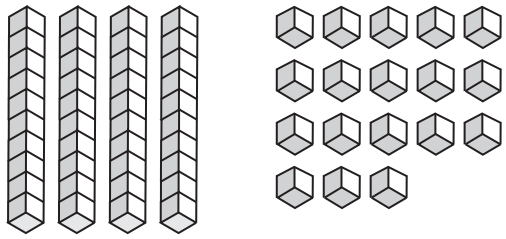

_____

2)

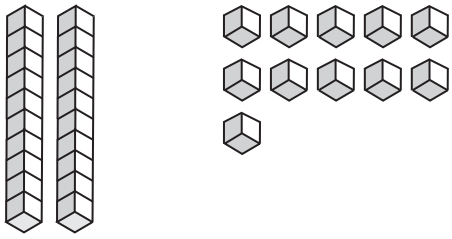

_____

3)

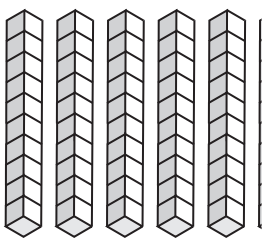

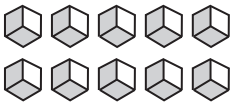

_____

5)

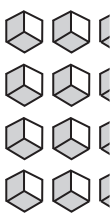

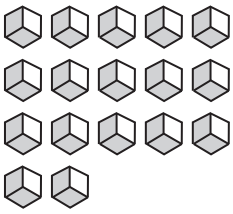

_____

7)

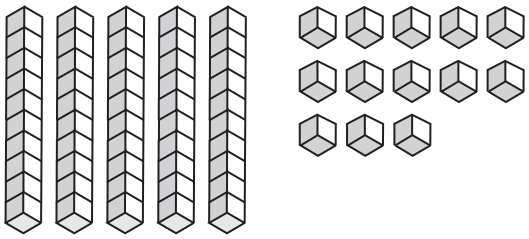

_____

8)

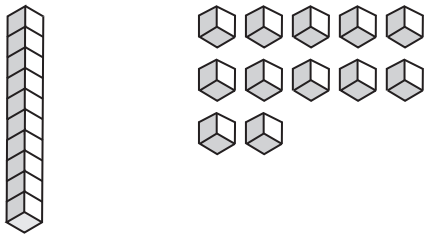

_____

PREVIEW

Gain complete access to the largest collection of worksheets in all subjects!

Members, please log in to download this worksheet.

Not a member? Please sign up to gain complete access.

www.mathworksheets4kids.com