Name : _____ Score : _____

L1S2

Place Value Blocks - 2 Digits

Write the number formed by base ten blocks.

1) 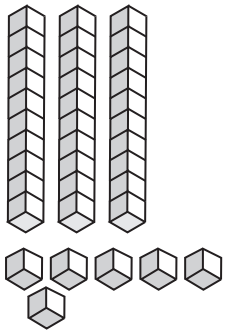

_____

2) 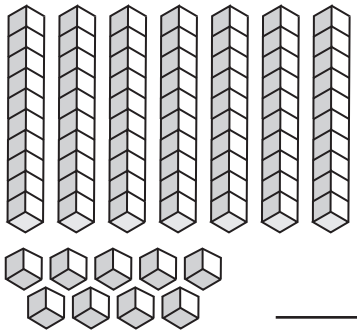

_____

3) 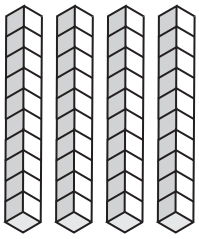

_____

5) 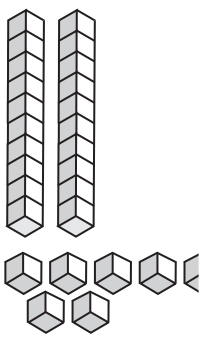

_____

7) 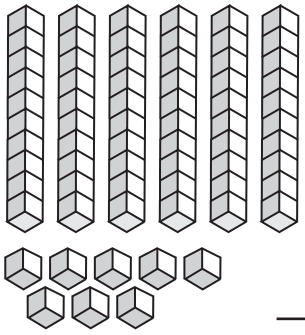

_____

8) 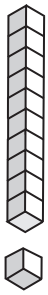

_____

PREVIEW

Gain complete access to the largest collection of worksheets in all subjects!

Members, please log in to download this worksheet.

Not a member? Please sign up to gain complete access.

www.mathworksheets4kids.com