Name : _____

Picture Subtraction

A Count and subtract.

1)

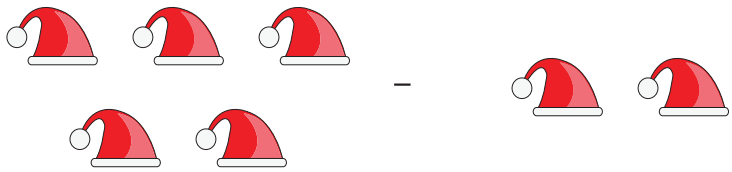

_ _ =

2)

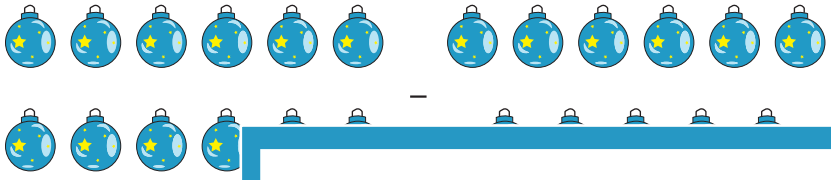

_ _ =

3)

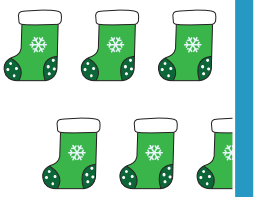

B Write the subtr ure model.

1)

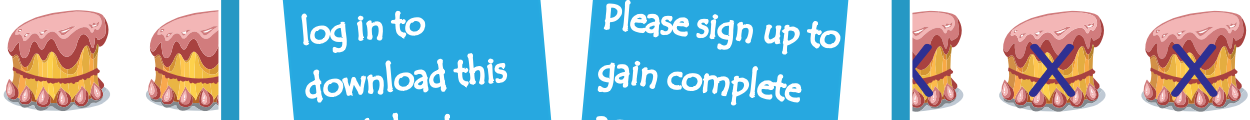

_____ _____

2)

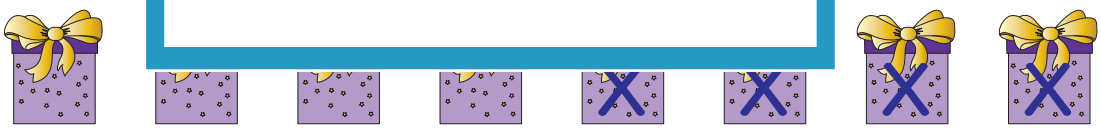

_____ _ _____ = _____

3)

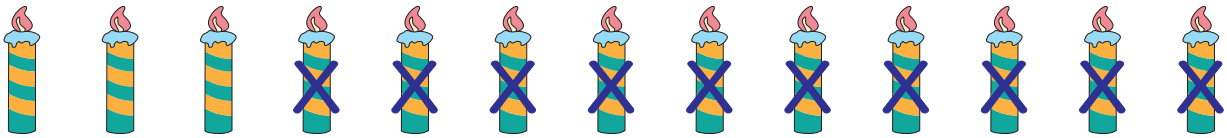

_____ _ _____ = _____

PREVIEW

Gain complete access to the largest collection of worksheets in all subjects!

Members, please log in to download this worksheet.

Not a member? Please sign up to gain complete access.

www.mathworksheets4kids.com