Name : _____

Comparing 3-Digit Numbers - Base Ten Blocks

Sheet 3

Count the base-ten blocks in each set, and compare using <, >, or =.

1) 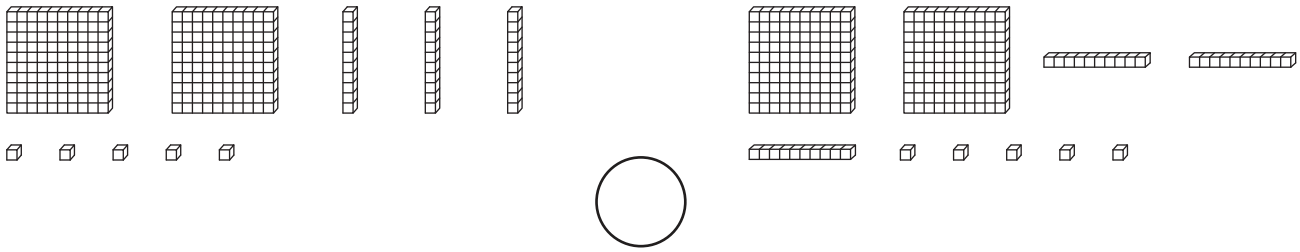

2) 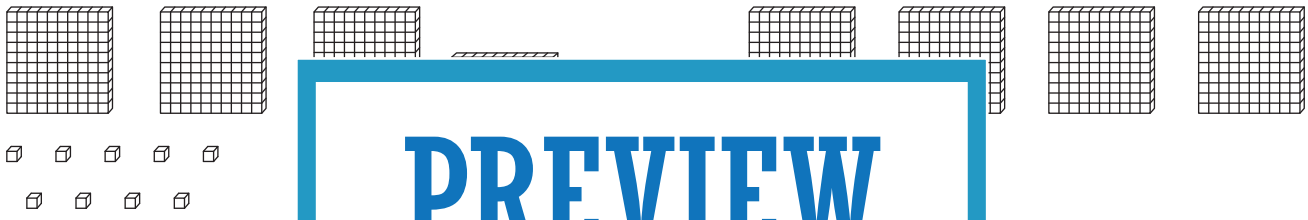

3) 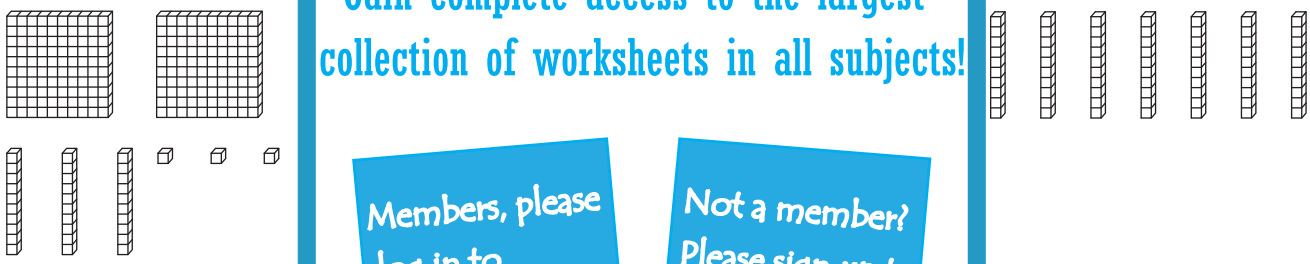

4) 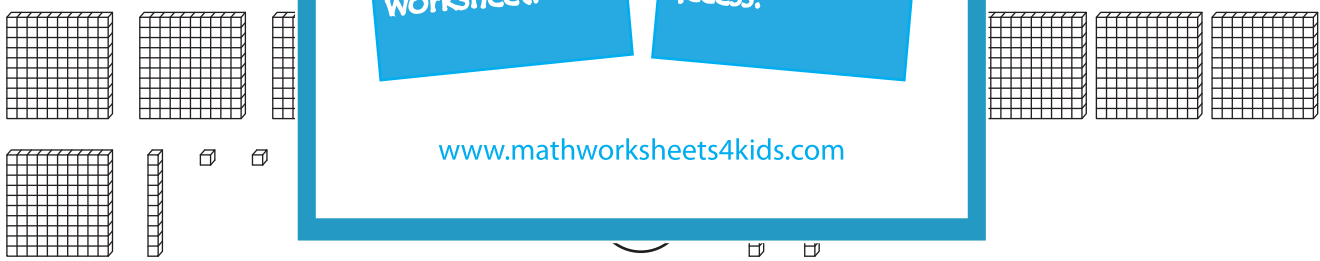

5) 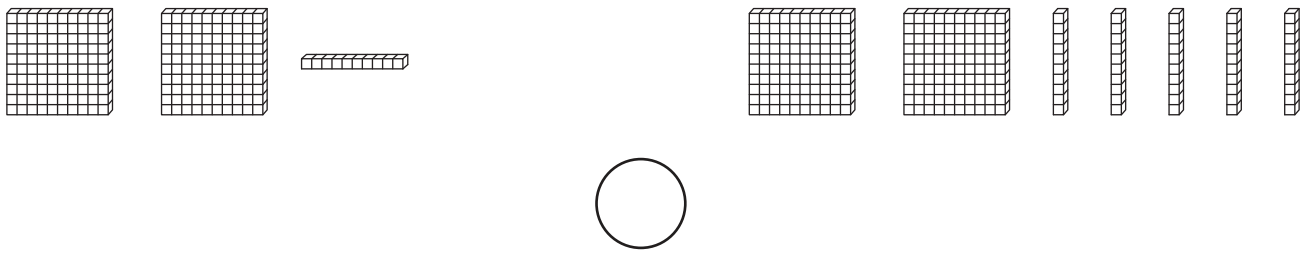

PREVIEW

Gain complete access to the largest collection of worksheets in all subjects!

Members, please log in to download this worksheet.

Not a member? Please sign up to gain complete access.

www.mathworksheets4kids.com