Name : _____

Add & Match - Money

Sheet 1

Add the prices of the items, and match them with the equivalent values.

1)

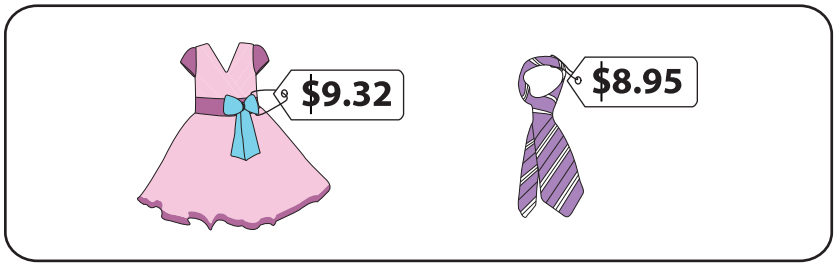

$10.01

2)

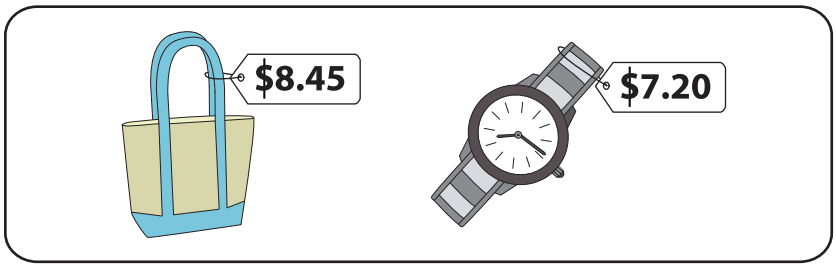

$18.27

3)

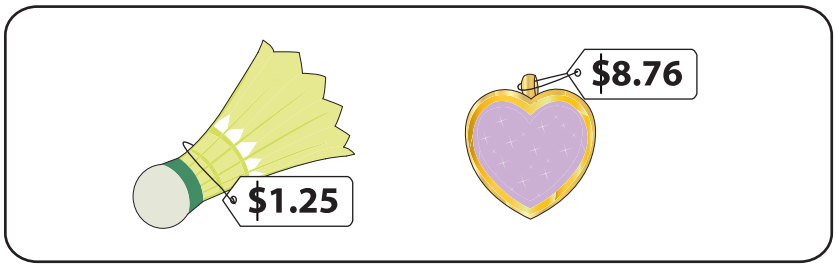

$12.37

4)

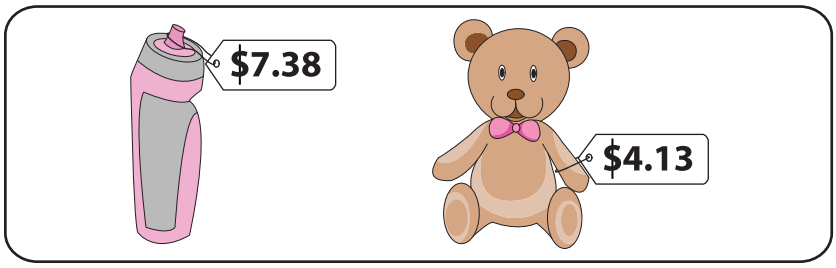

$13.03

5)

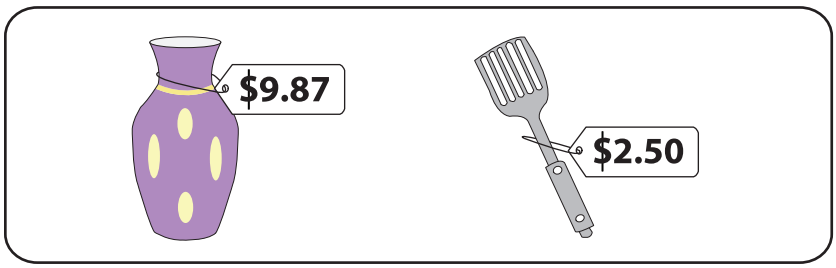

$15.65

6)

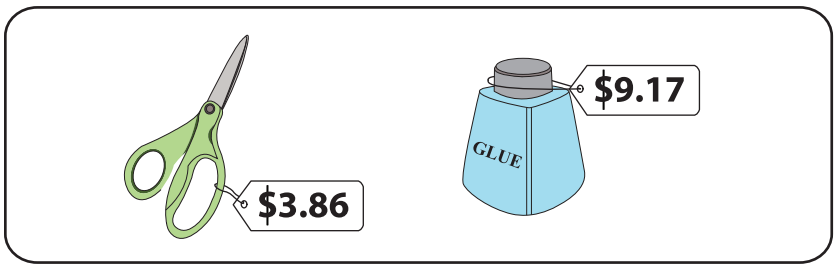

$11.51