Name : _____

What Can You Buy?

Sheet 2

Count the coins and circle what you can buy.

1)

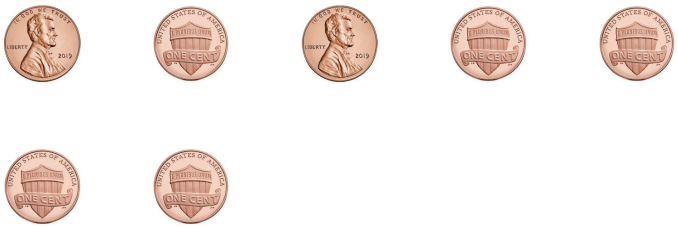

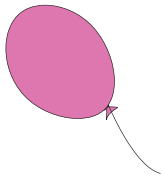

8¢

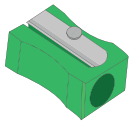

5¢

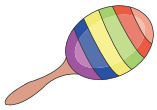

9¢

2)

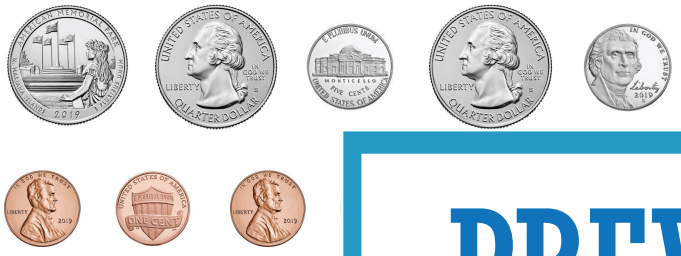

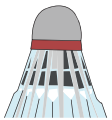

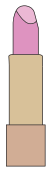

$1.02

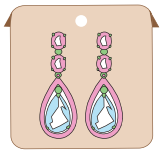

89¢

3)

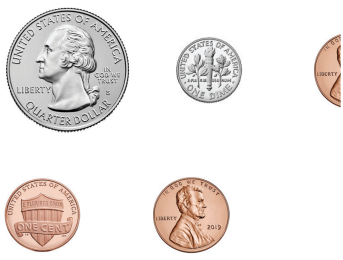

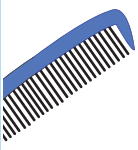

41¢

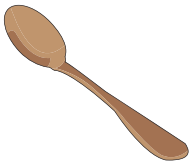

44¢

4)

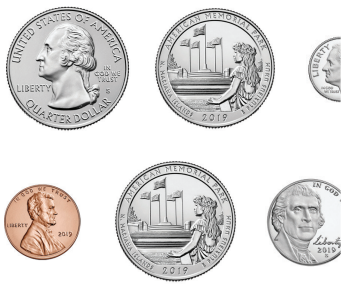

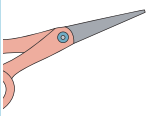

$1.86

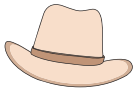

$2.02

5)

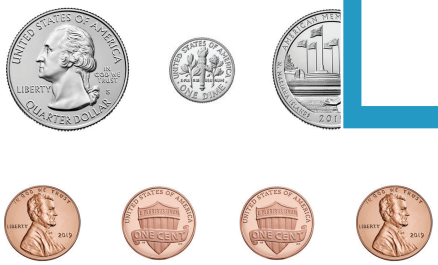

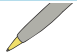

95¢

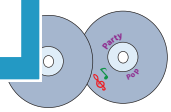

99¢

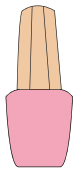

93¢

6)

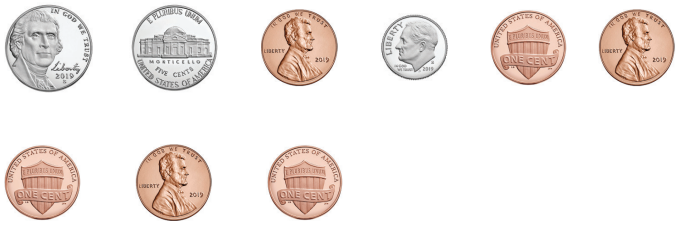

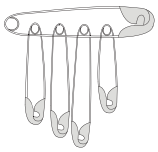

31¢

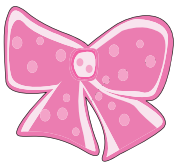

24¢

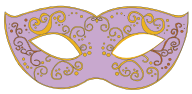

28¢

PREVIEW

Gain complete access to the largest collection of worksheets in all subjects!

Members, please log in to download this worksheet.

Not a member? Please sign up to gain complete access.

www.mathworksheets4kids.com