Name: _____

Comparing Coins

Sheet 1

Count the coins in each pouch. Use <, > or = symbols to compare the money.

1)

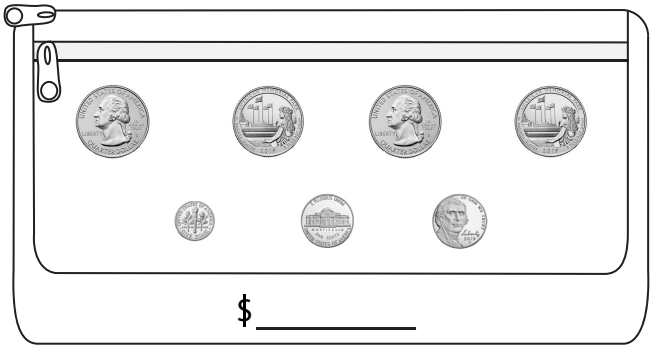

$ _____

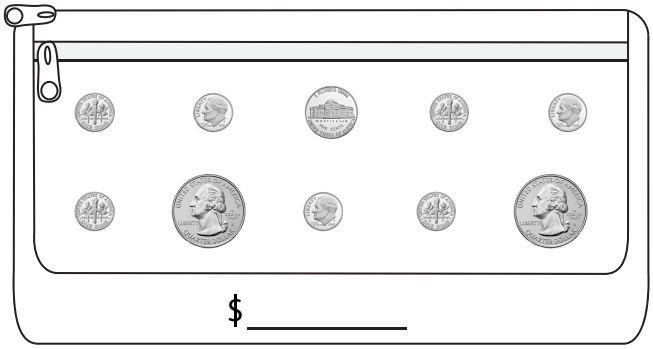

$ _____

2)

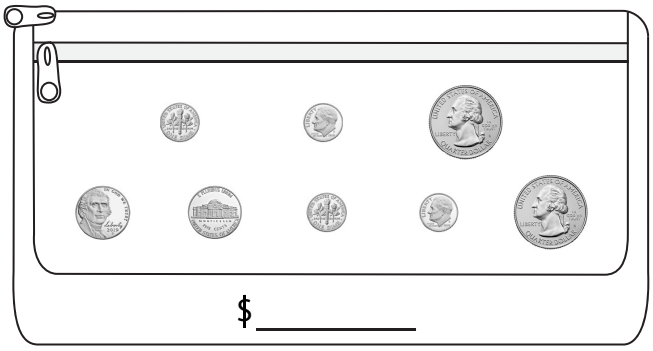

$ _____

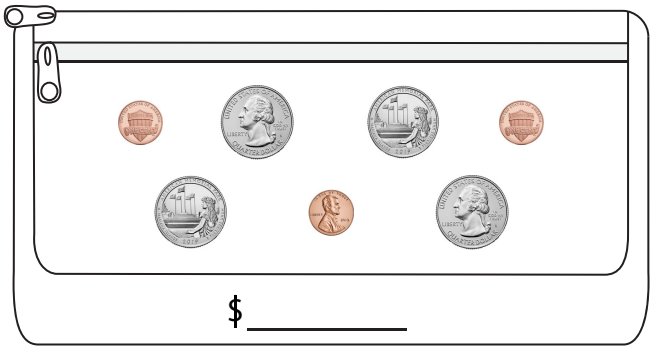

$ _____

3)

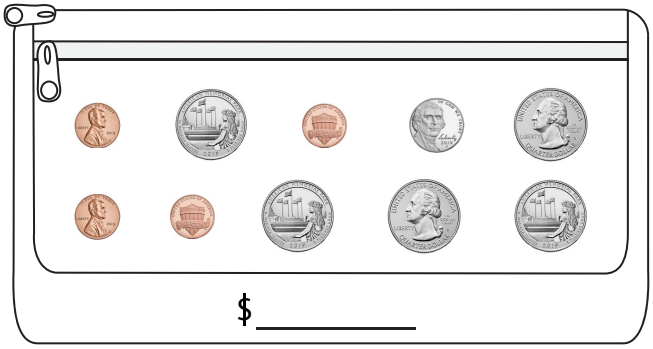

$ _____

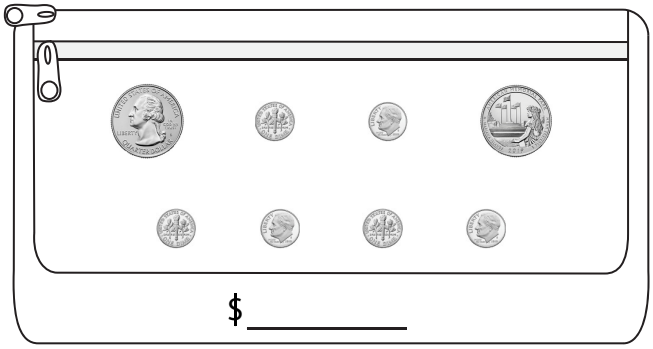

$ _____

4)

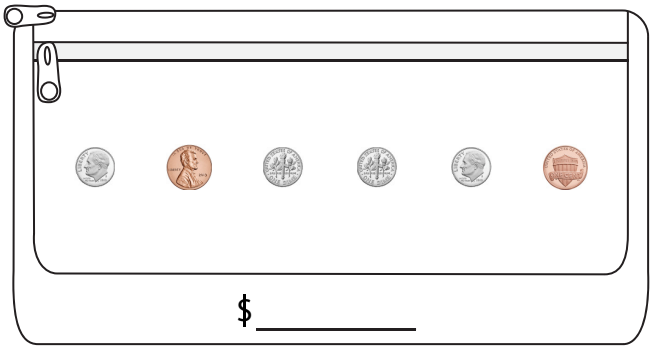

$ _____

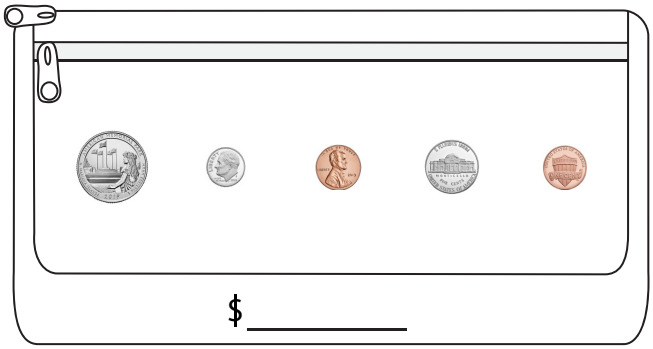

$ _____

5)

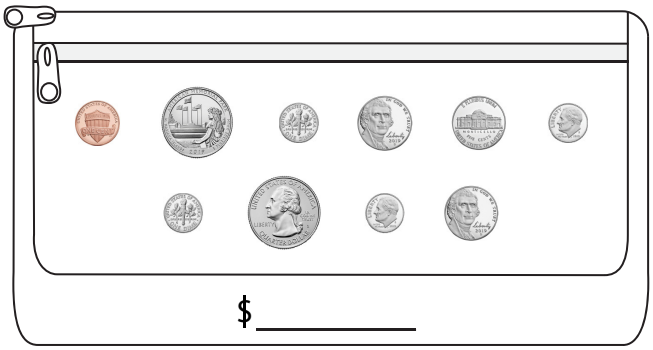

$ _____

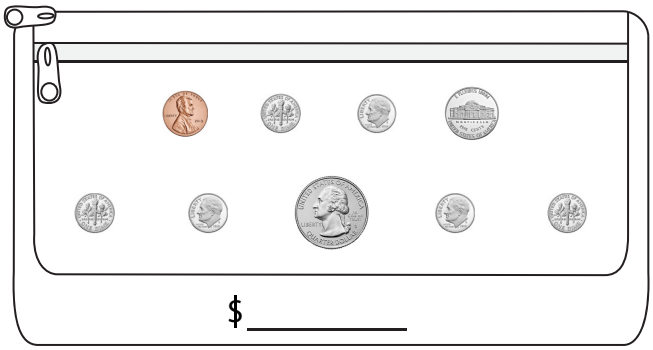

$ _____