Name: _____

Who has More?

Sheet 3

How much money does each child have in her/his pouch? Use < or > symbols to figure out who has more?

1)

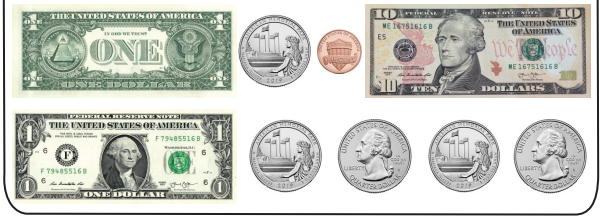

Owen has $ _____

_____

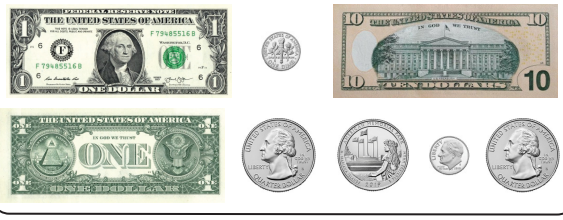

Mason has $ _____

2)

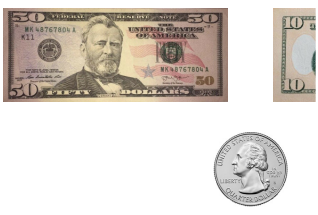

Lucas has $ _____

_____

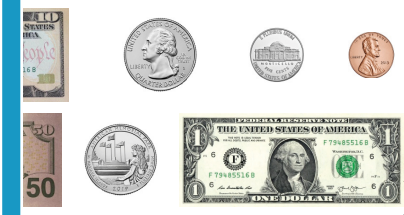

has $ _____

3)

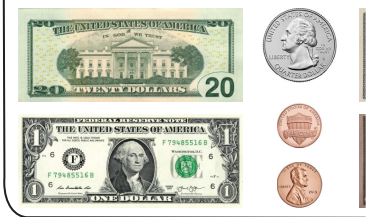

Brian has $ _____

_____

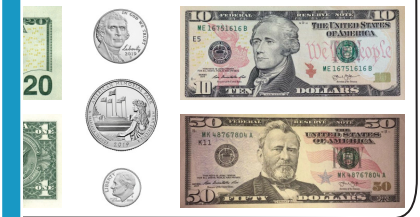

has $ _____

4)

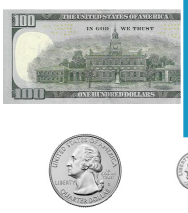

Liam has $ _____

_____

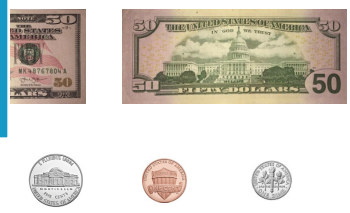

has $ _____

5)

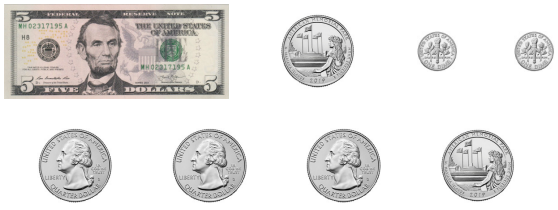

Gregor has $ _____

_____

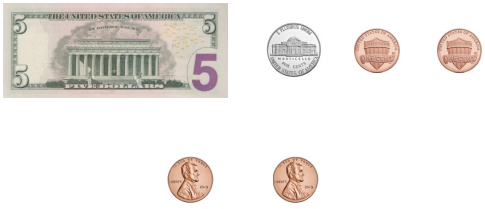

Caitlyn has $ _____

PREVIEW

Gain complete access to the largest collection of worksheets in all subjects!

Members, please log in to download this worksheet.

Not a member? Please sign up to gain complete access.

www.mathworksheets4kids.com