Name : _____

Sheet 1

Making Change

Calculate the change for each set of items you buy.

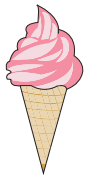	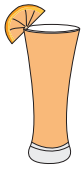	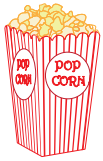	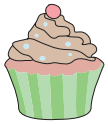	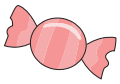	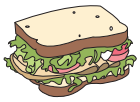
$1.75	**$2.23**	**$5.64**	**$6.80**	**$0.40**	**$3.85**

1) 2 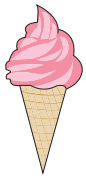 + 4 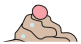 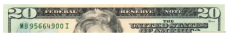 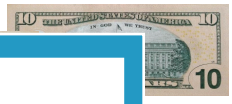 _____

2) 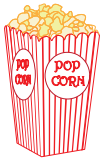 + 5 _____

3) 7 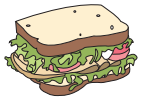 + 3 _____

4) 8 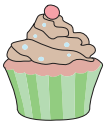 + _____

5) 9 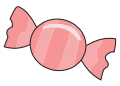 + 6 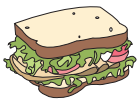 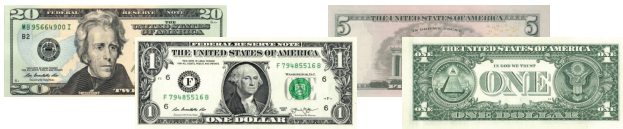 _____

6) 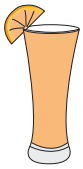 + 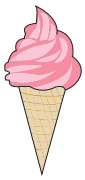 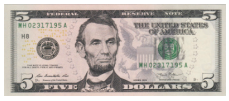 _____

PREVIEW

Gain complete access to the largest collection of worksheets in all subjects!

Members, please log in to download this worksheet.

Not a member? Please sign up to gain complete access.

www.mathworksheets4kids.com