Name : _____

Money Conversion

Sheet 3

A) Convert cents to dollars.

1) 28¢ = _____

2) 3¢ = _____

3) 106¢ = _____

4) 77¢ = _____

5) 435¢ = _____

6) 699¢ = _____

7) 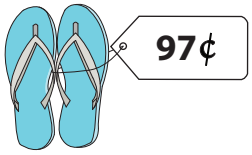

= 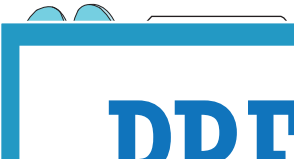

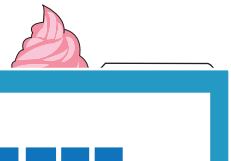
= 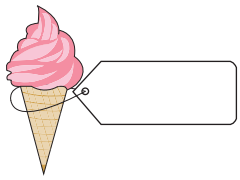

9) John bought a clay p e spend to get the pot?

_____

PREVIEW

Gain complete access to the largest collection of worksheets in all subjects!

Members, please log in to download this worksheet.

Not a member? Please sign up to gain complete access.

www.mathworksheets4kids.com

B) Convert dollars to

1) $3.60 = _____

3) $1.00 = _____

5) $0.55 = _____

7) 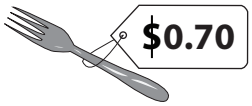

= 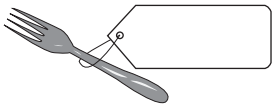

8) 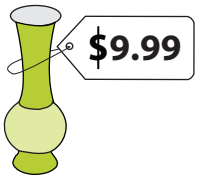

= 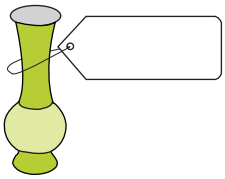

9) Julie buys vanilla wafers for $1.42. How many cents does she spend?

_____