Name : _____

Sheet 1

Buying with Bills and Coins

Buy each item using as few bills and coins as possible.

1)

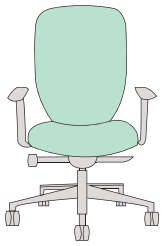

$280.23

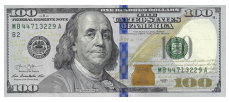
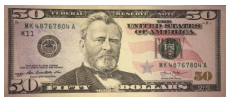
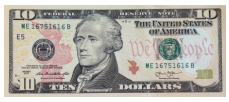
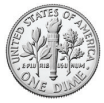
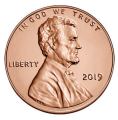

2)

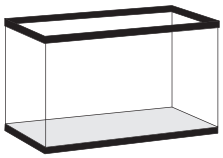

$35.15

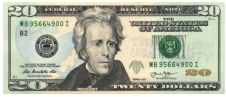
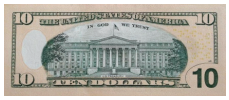
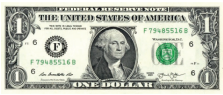
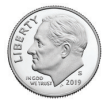
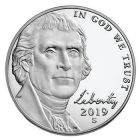

3)

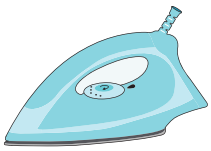

$64.30

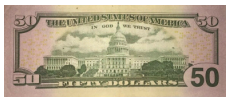
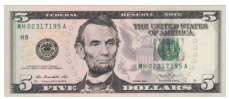
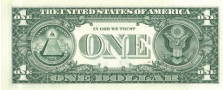
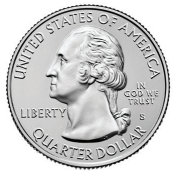
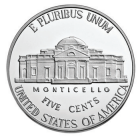

4)

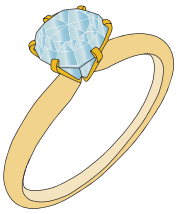

$42.63

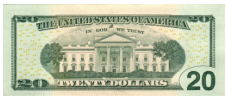
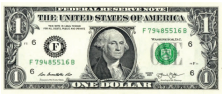
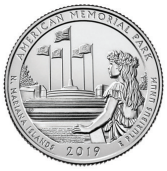
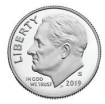
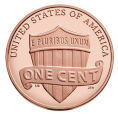

5)

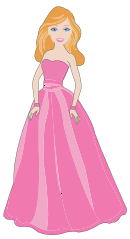

$51.90

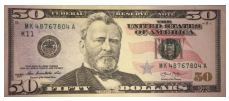
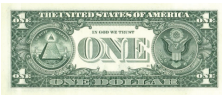
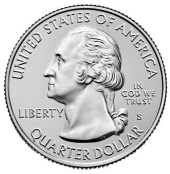
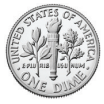
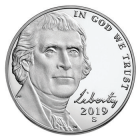