Name : _____

Buying with Bills and Coins

Sheet 2

Buy each item using as few bills and coins as possible.

1) 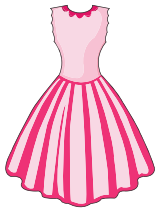

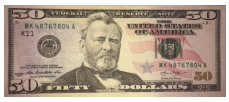

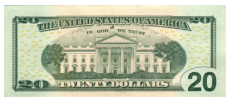

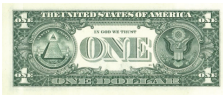

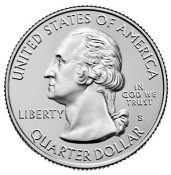

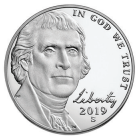

$92.60

2) 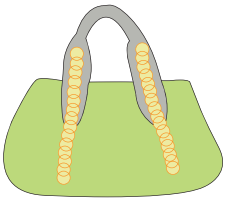

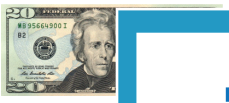

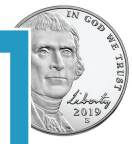

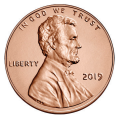

$40.56

3) 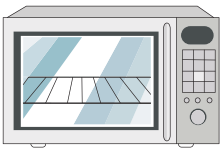

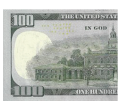

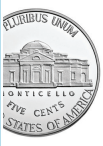

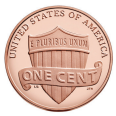

$170.07

4) 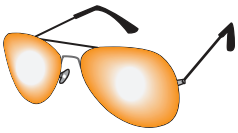

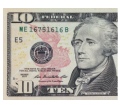

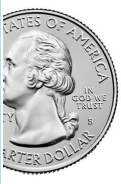

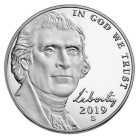

$39.50

5) 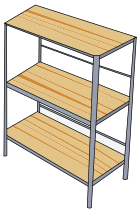

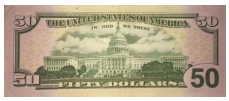

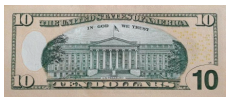

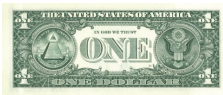

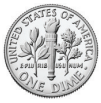

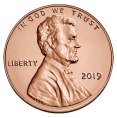

$63.76

PREVIEW

Gain complete access to the largest collection of worksheets in all subjects!

Members, please log in to download this worksheet.

Not a member? Please sign up to gain complete access.

www.mathworksheets4kids.com