Name : _____

Counting to 10

Sheet 3

Count the number of objects in each set, and circle the correct number.

1)

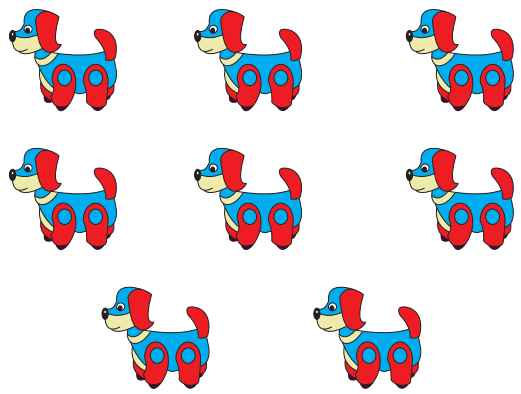

4 5 6

2)

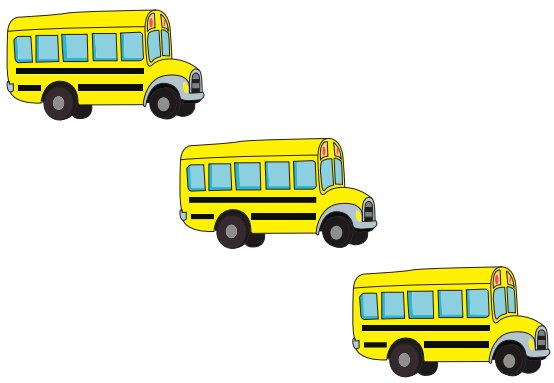

3 4 5

3)

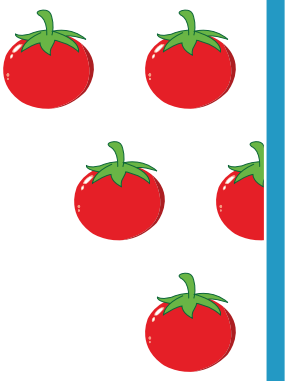

6 7 8

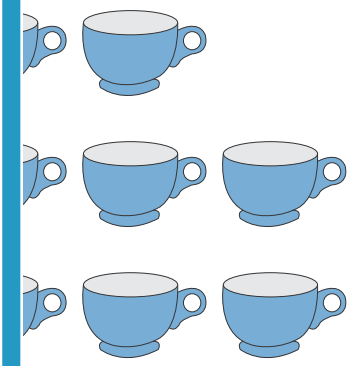

8 9 10

5)

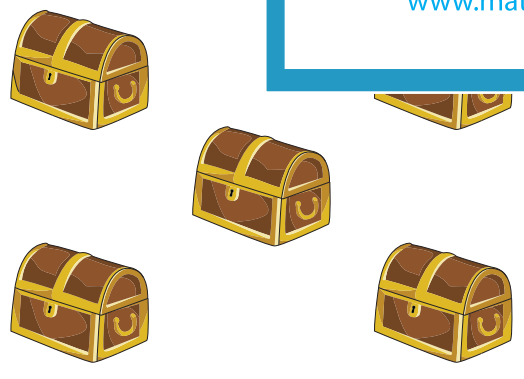

4 5 6 7 8

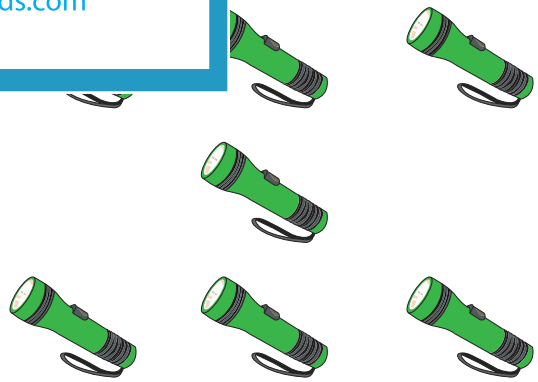

3 4 5 6 7

PREVIEW

Gain complete access to the largest collection of worksheets in all subjects!

Members, please log in to download this worksheet.

Not a member? Please sign up to gain complete access.

www.mathworksheets4kids.com