Name : _____

Counting to 20

Sheet 1

Count the number of objects in each section, and circle the correct number.

1)

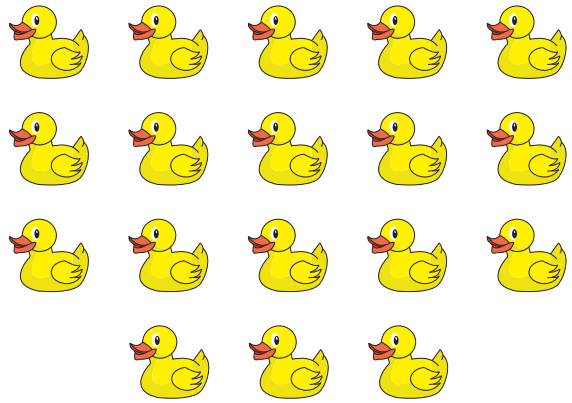

16 17 18 19

2)

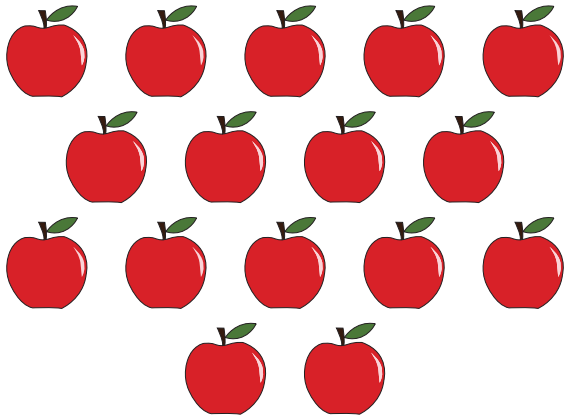

14 15 16 17

3)

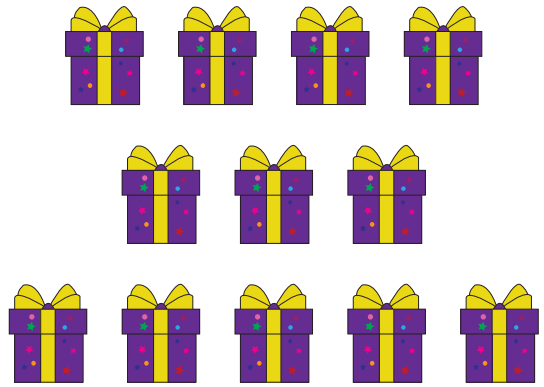

11 12 13 14

4)

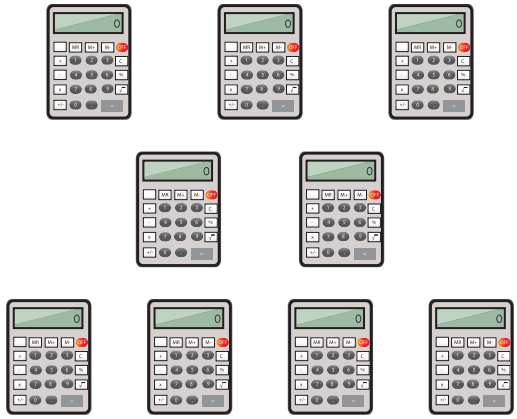

9 10 11 12

5)

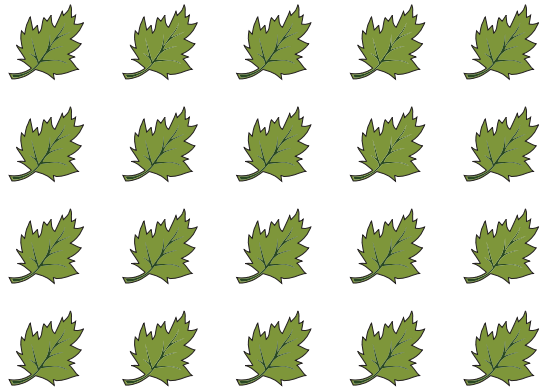

17 18 19 20

6)

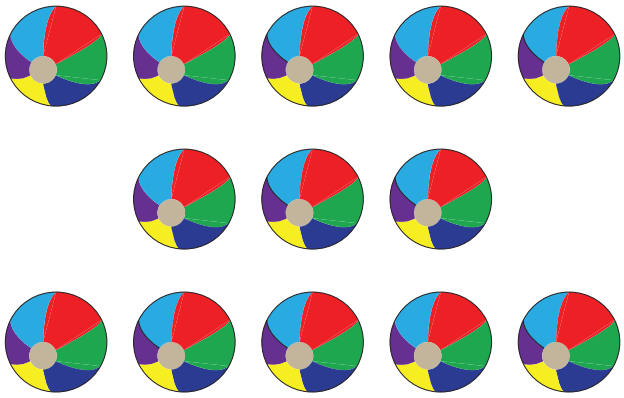

13 14 15 16