Name : _____

# Counting to 20

Sheet 2

Count the number of objects in each section, and circle the correct number.

1)

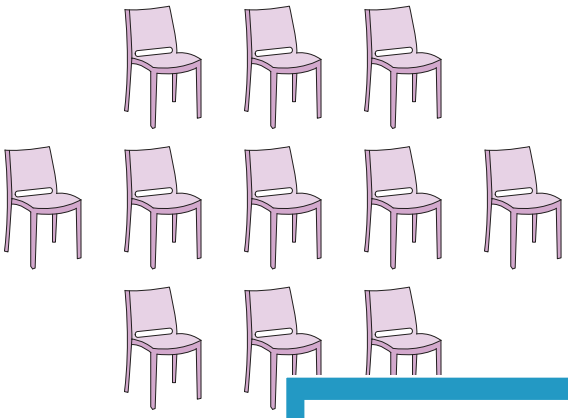

11 12

2)

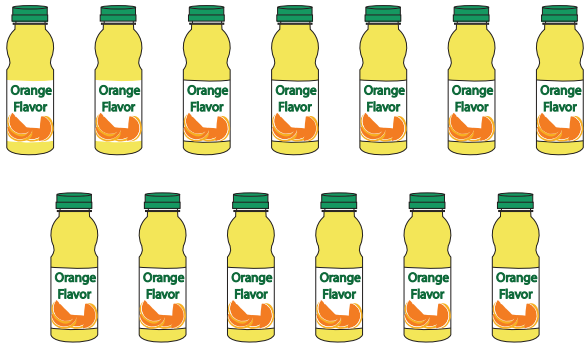


13 14

3)

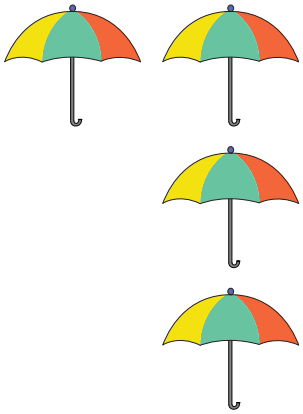

5 6

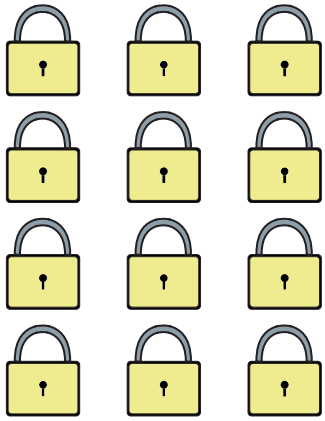

19 20

5)

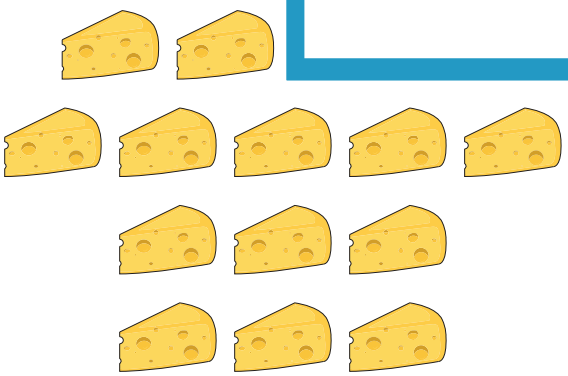

14 15 16 17

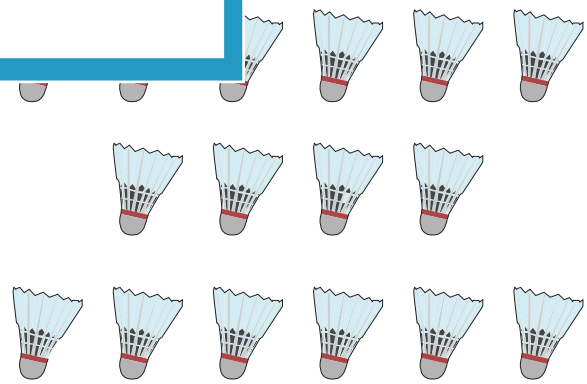

13 14 15 16

PREVIEW

Gain complete access to the largest collection of worksheets in all subjects!

Members, please log in to download this worksheet.

Not a member? Please sign up to gain complete access.

www.mathworksheets4kids.com