Name : _____

Count and Compare

Sheet 3

1)

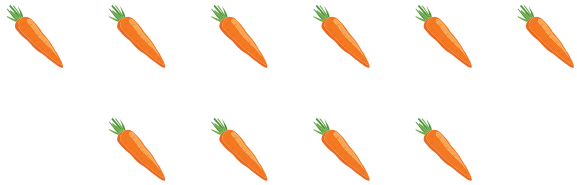

How many 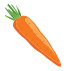 ? _____

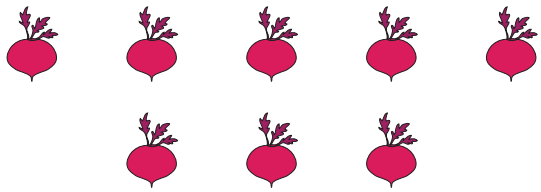

How many 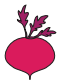 ? _____

Which of these are more? ☐ 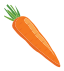 ☐ 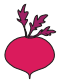

2)

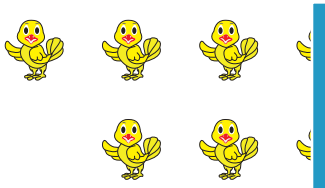

How many 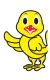

Which c

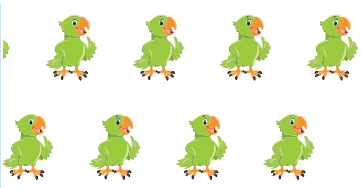

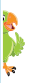 ? _____

☐ 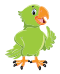

3)

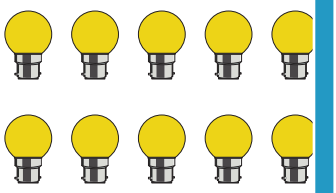

How many 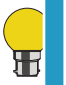

Which c

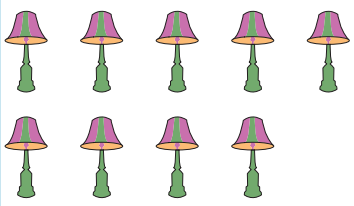

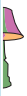 ? _____

☐ 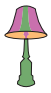

4)

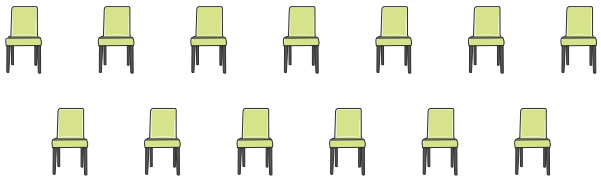

How many 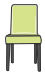 ? _____

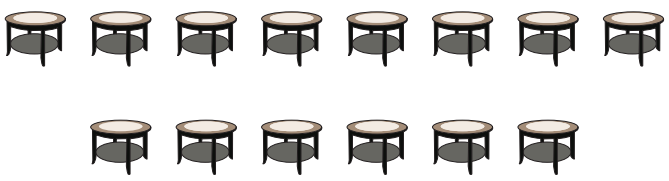

How many 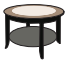 ? _____

Which of these are fewer? ☐ 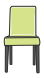 ☐ 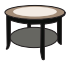

PREVIEW

Gain complete access to the largest collection of worksheets in all subjects!

Members, please log in to download this worksheet.

Not a member? Please sign up to gain complete access.

www.mathworksheets4kids.com