Name : _____

Dividing Decimals by Whole Numbers

Sheet 1

Find the quotient using the visual models.

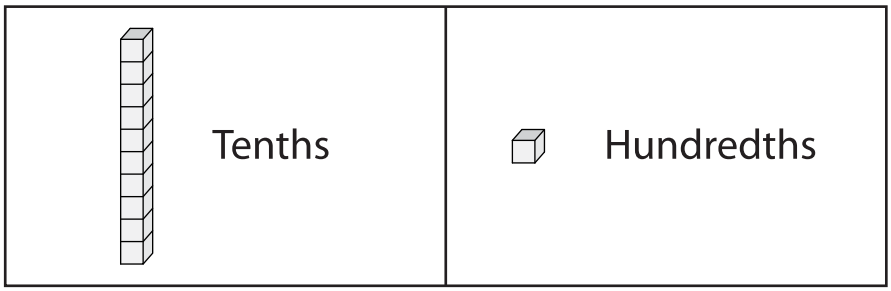

1)

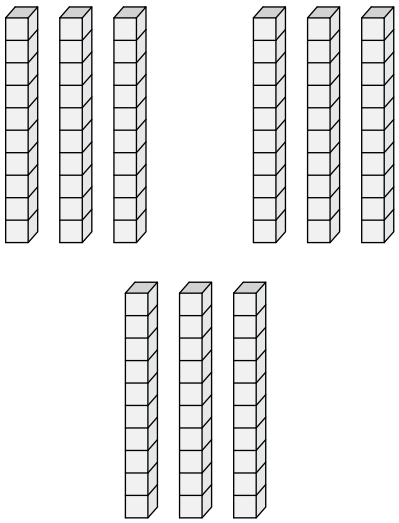

0.9 ÷ 3 = _____

2)

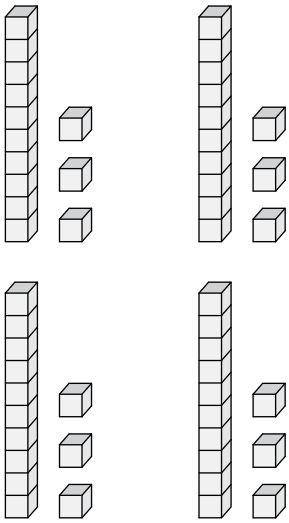

0.52 ÷ 4 = _____

3)

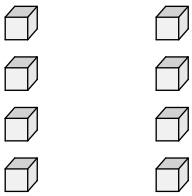

0.08 ÷ 2 = _____

4)

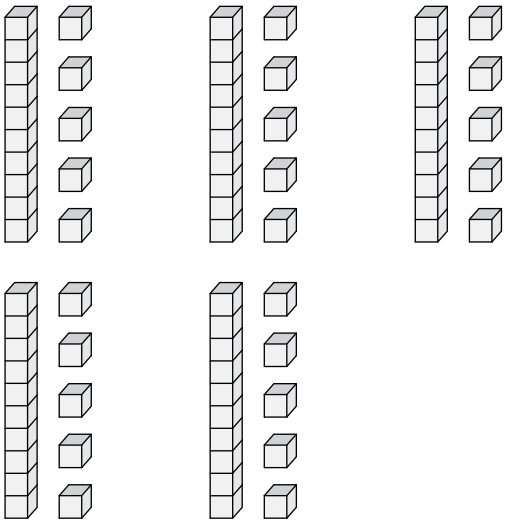

0.75 ÷ 5 = _____