Name : _____ Score : _____

Ordering Decimals

Decreasing: S2

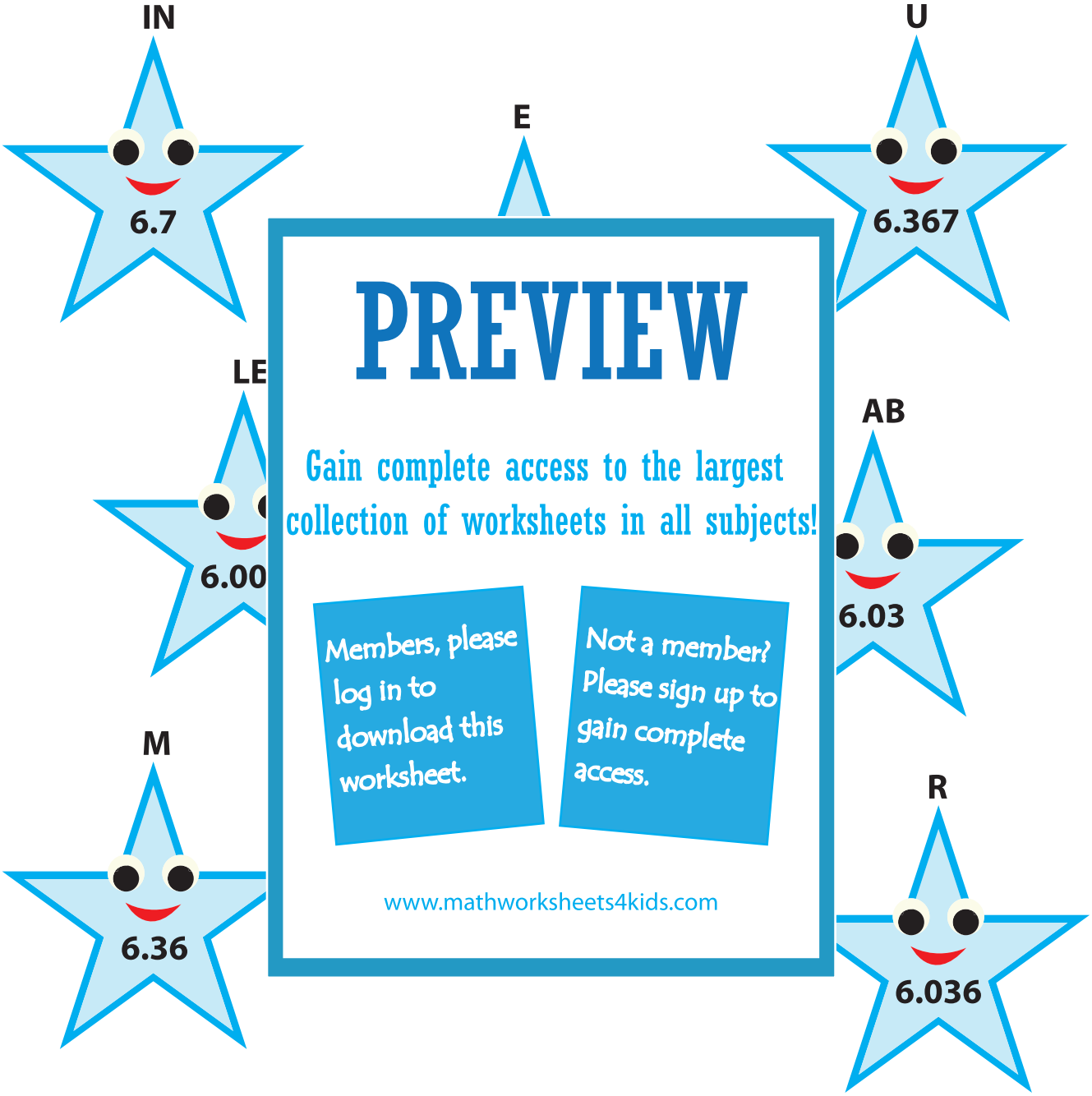

Arrange the decimals displayed on the stars in decreasing order. Line-up the corresponding letters to solve the riddle below.

PREVIEW

Gain complete access to the largest collection of worksheets in all subjects!

Members, please log in to download this worksheet.

Not a member? Please sign up to gain complete access.

www.mathworksheets4kids.com

How many stars are twinkling in the night sky?

_____