Name : _____

Division

Sheet 3

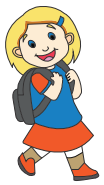

A) There are 22 pencils in a box. Divide them equally between two students by drawing an equal number of pencils in each box.

How many penc _____

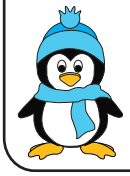

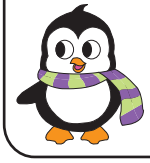

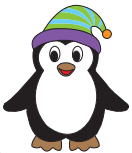

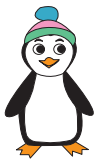

B) Penguins love to eat fis s by drawing equal number of fish in each b

How many fish does each penguin get? _____

PREVIEW

Gain complete access to the largest collection of worksheets in all subjects!

Members, please log in to download this worksheet.

Not a member? Please sign up to gain complete access.

www.mathworksheets4kids.com