Name : _____

Division Models

Sheet 3

1)

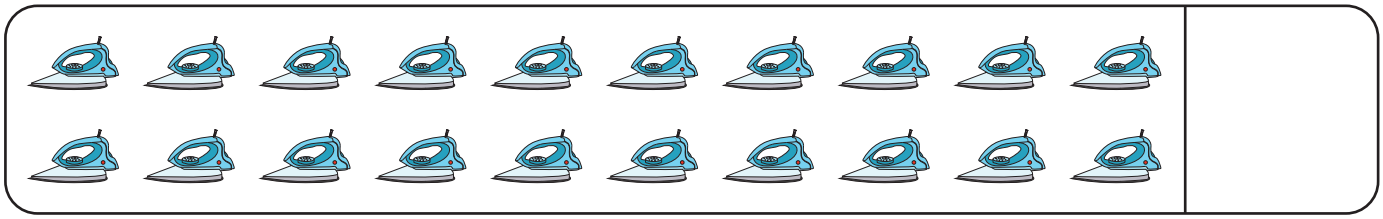

How many groups of 5?

2)

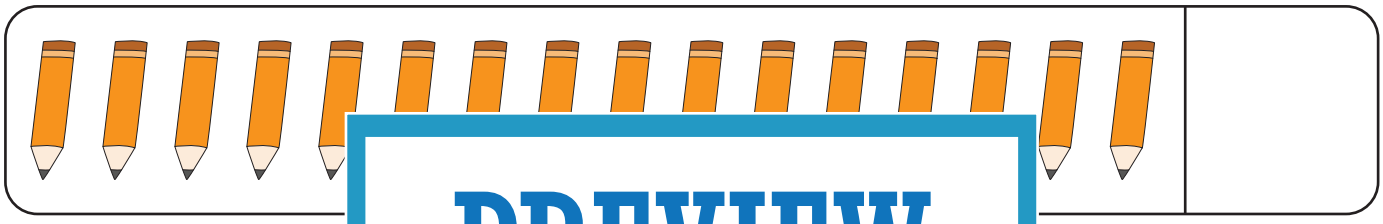

How many groups of 8?

3)

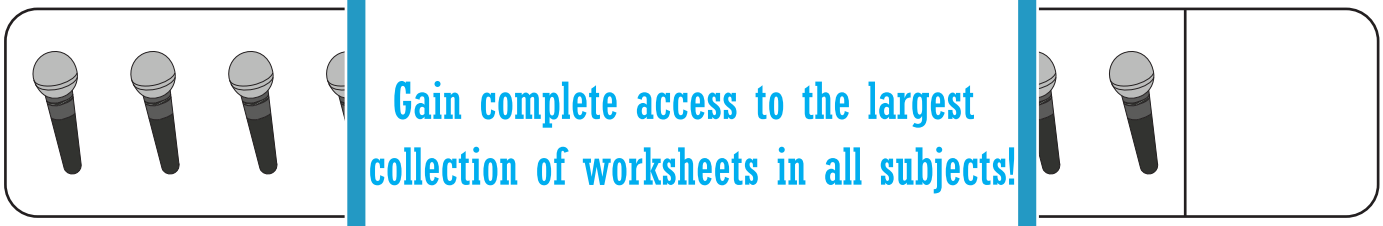

How many grou

4)

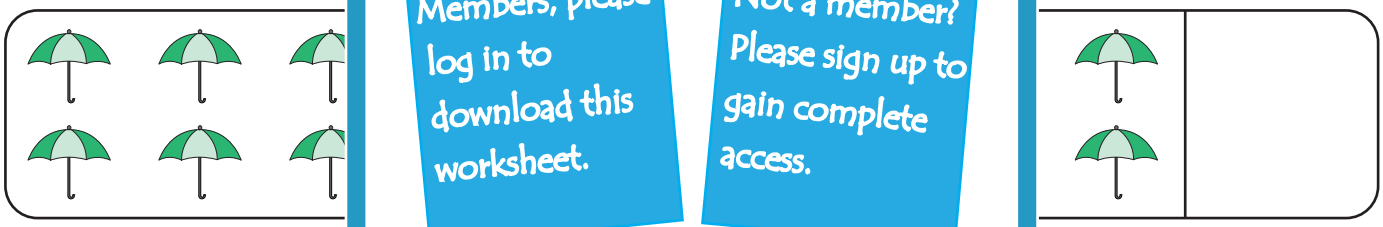

How many grou

5)

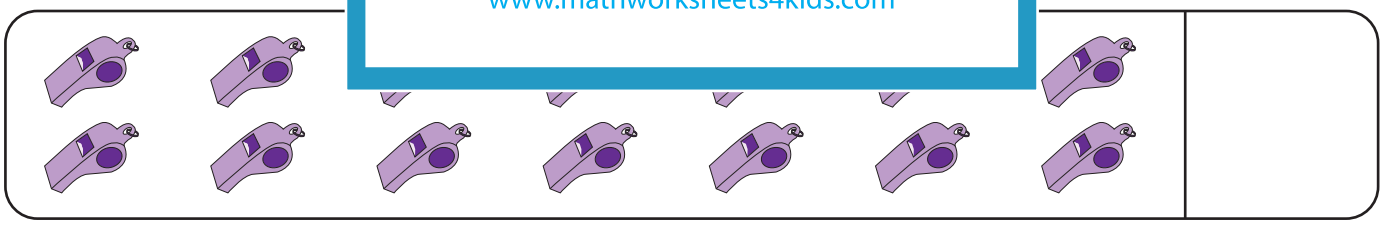

How many grou

6)

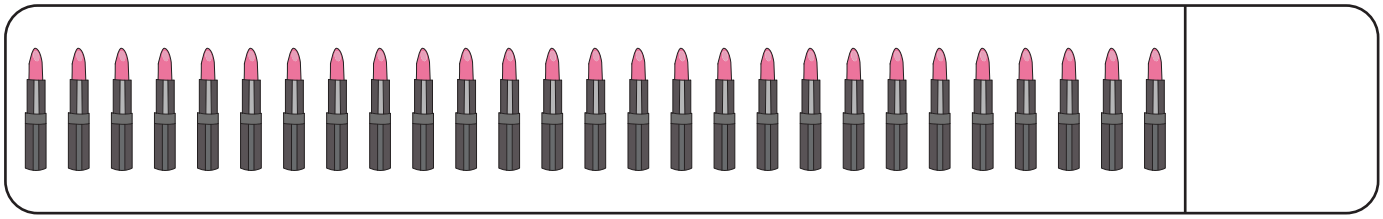

How many groups of 9?

PREVIEW

Gain complete access to the largest collection of worksheets in all subjects!

Members, please log in to download this worksheet.

Not a member? Please sign up to gain complete access.

www.mathworksheets4kids.com