Name : _____

Cost of Objects

Sheet 2

Find the cost of the objects.

1) 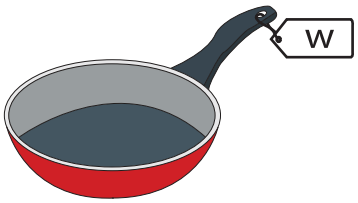

− 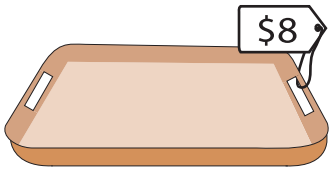

= $10 ; w = _____

2) 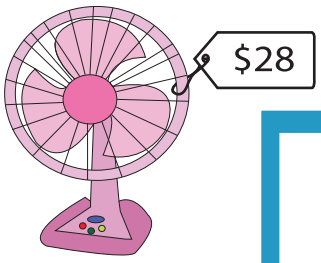

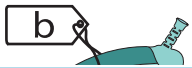

; b = _____

3) 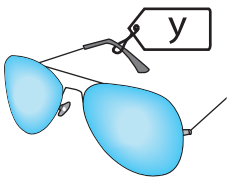

; y = _____

4) 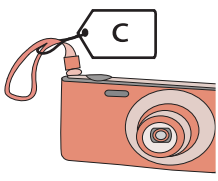

; c = _____

5) 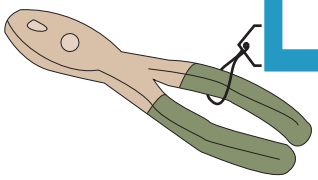
− 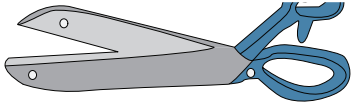
= $62 ; k = _____

6) 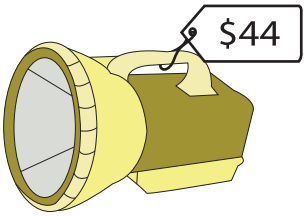

+ 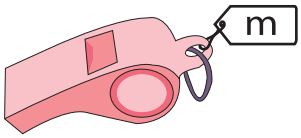

= $51 ; m = _____

PREVIEW

Gain complete access to the largest collection of worksheets in all subjects!

Members, please log in to download this worksheet.

Not a member? Please sign up to gain complete access.

www.mathworksheets4kids.com