Name : _____

Fact Family - Addition & Subtraction

Sheet 1

Find the missing number in each number bond and write four different facts.

1)

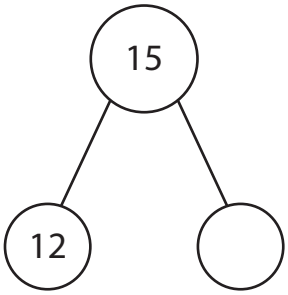

____ + ____ = ____

____ + ____ = ____

____ − ____ = ____

____ − ____ = ____

2)

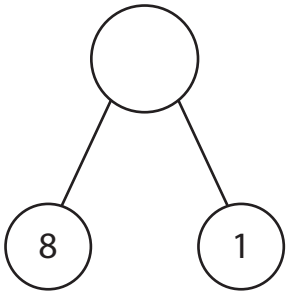

3)

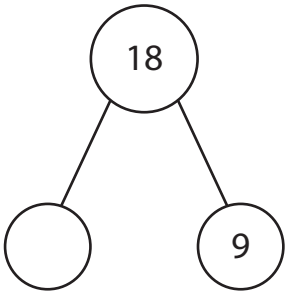

____ + ____ = ____

____ + ____ = ____

____ − ____ = ____

____ − ____ = ____

4)

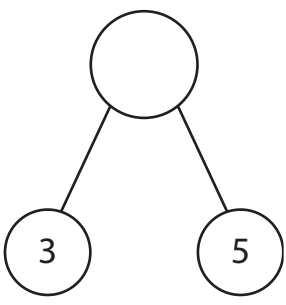

____ + ____ = ____

____ + ____ = ____

____ − ____ = ____

____ − ____ = ____

____ + ____ = ____

____ + ____ = ____

____ − ____ = ____

____ − ____ = ____

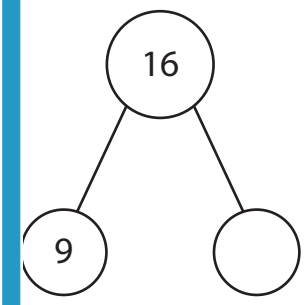

____ + ____ = ____

____ + ____ = ____

____ − ____ = ____

____ − ____ = ____

PREVIEW

Gain complete access to the largest collection of worksheets in all subjects!

Members, please log in to download this worksheet.

Not a member? Please sign up to gain complete access.

www.mathworksheets4kids.com