Name : _____

Identifying Fractions

Sheet 3

1) Which of the following models represents the fraction $\frac{4}{5}$?

a) 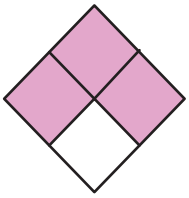

b) 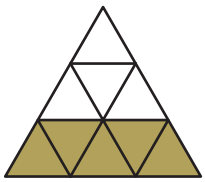

c) 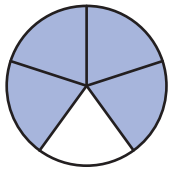

d) 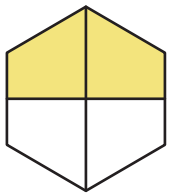

2) Which of the following models does not represent the fraction $\frac{1}{6}$?

a) 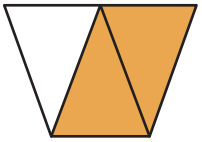

d) 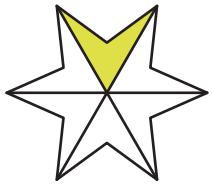

3) Which of the followi

a) 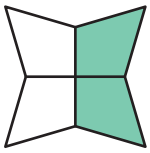

d) 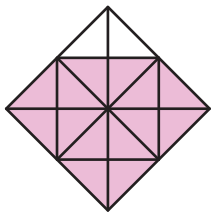

4) Which of the followi ?

a) 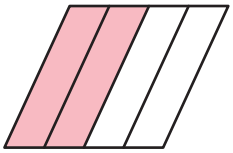

d) 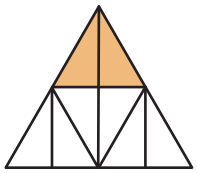

5) Which of the following models represents the fraction $\frac{5}{7}$?

a) 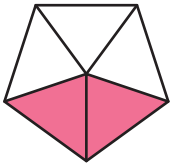

b) 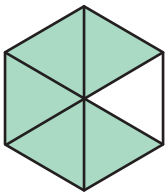

c) 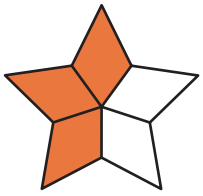

d) 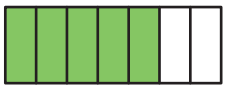

PREVIEW

Gain complete access to the largest collection of worksheets in all subjects!

Members, please log in to download this worksheet.

Not a member? Please sign up to gain complete access.

www.mathworksheets4kids.com