Name: _____

Functions - Mapping

Sheet 1

State whether each relation represents a function.

1)

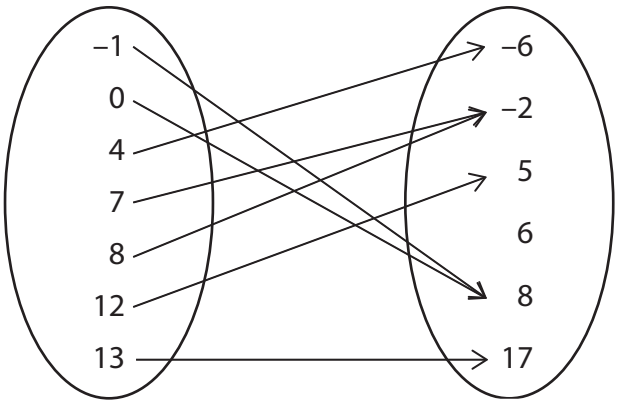

2)

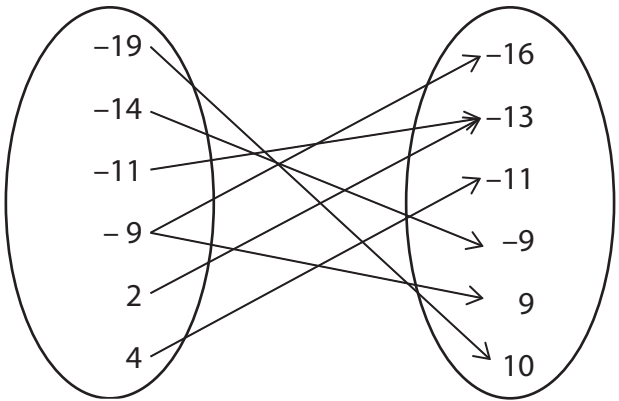

_____ _____

3)

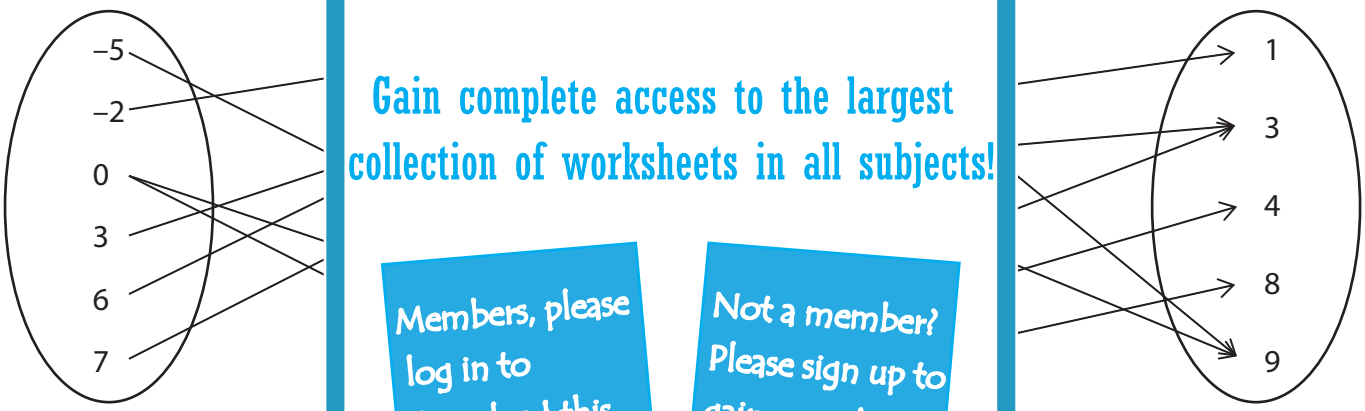

_____ _____

5)

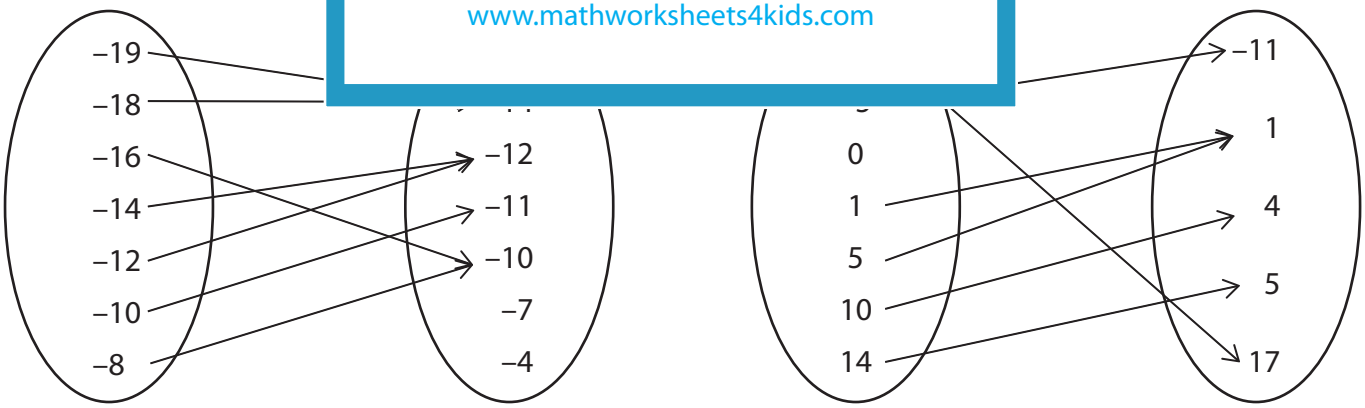

_____ _____

PREVIEW

Gain complete access to the largest collection of worksheets in all subjects!

Members, please log in to download this worksheet.

Not a member? Please sign up to gain complete access.

www.mathworksheets4kids.com