Name : _____

Count and Compare

Sheet 1

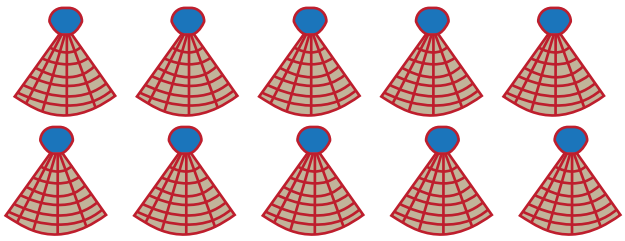

How many 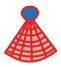 ? _____

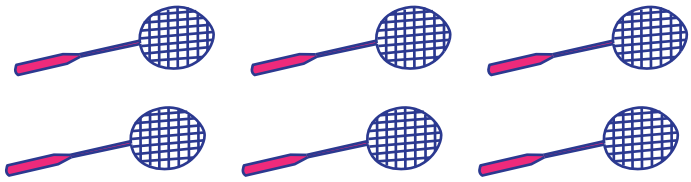

How many 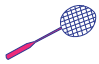 ? _____

Which of these are more? ☐ 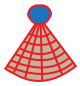 ☐ 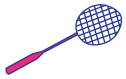

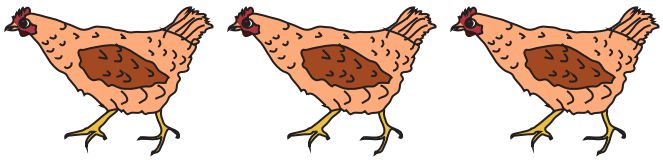

How many 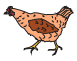 ? _____

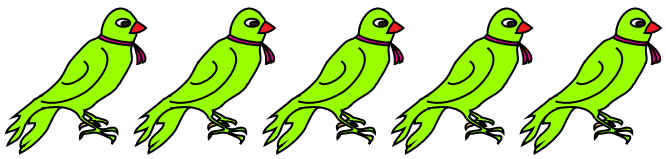

How many 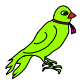 ? _____

Which of these are fewer? ☐ 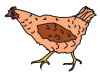 ☐ 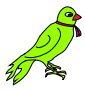

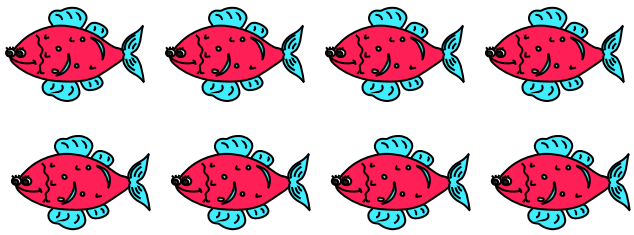

How many 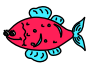 ? _____

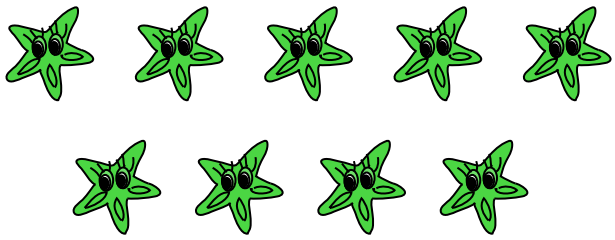

How many 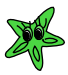 ? _____

Which of these are more? ☐ 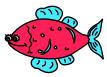 ☐ 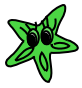