Name : _____ Score : _____

Comparing Integers

Sheet 1

A) Circle the greater integer in each fish bowl.

1) 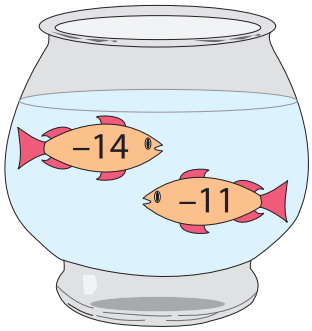

2) 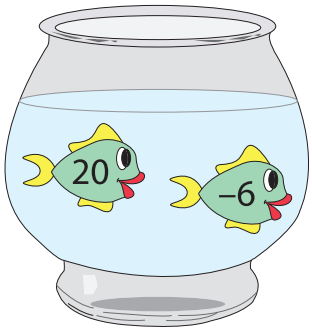

3) 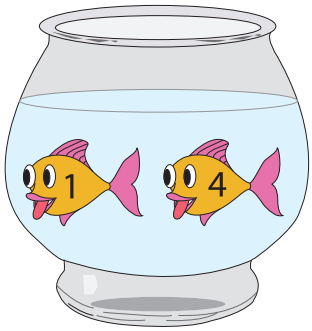

4) 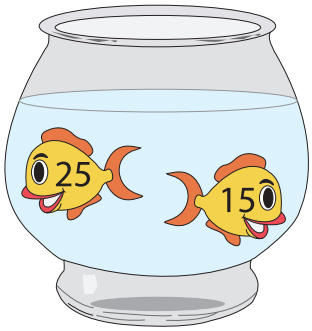

5) 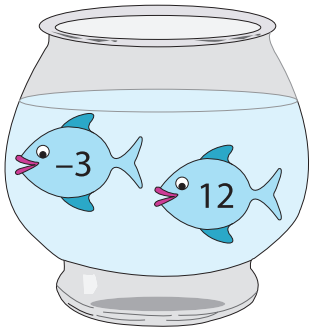

6) 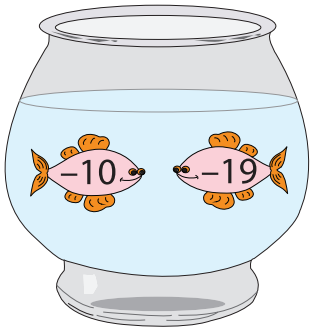

B) Circle the smaller integer in each fish bowl.

1) 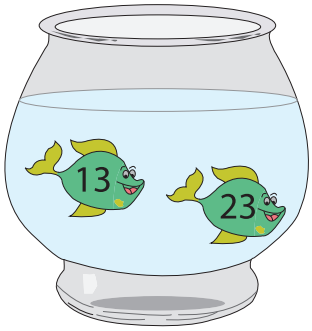

2) 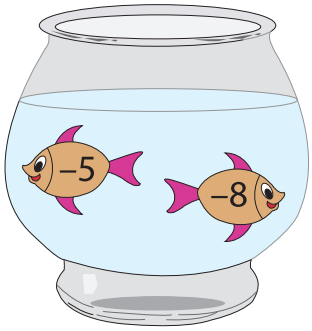

3) 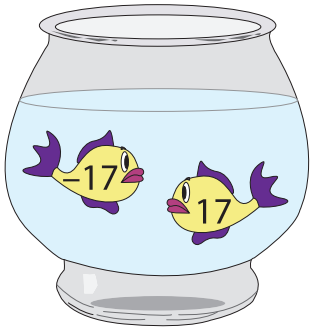

4) 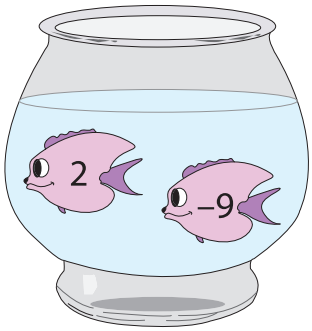

5) 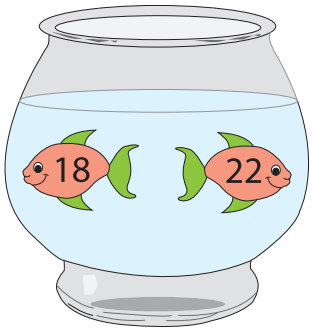

6) 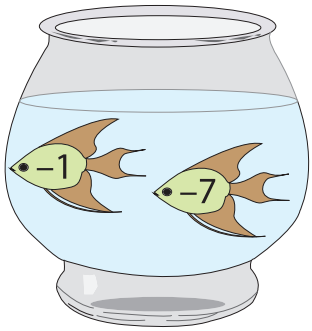