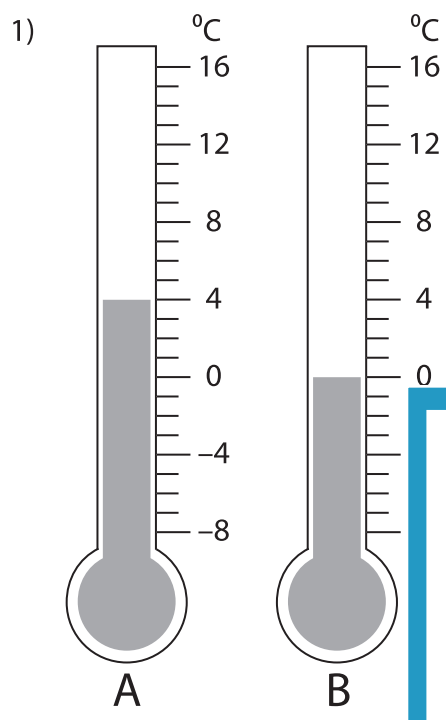



Comparing temperatures - Thermometer

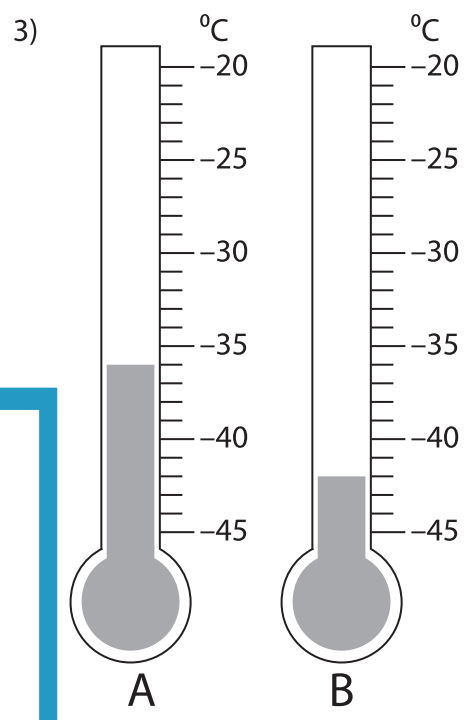
Compare each pair of thermometers and choose the correct answer.



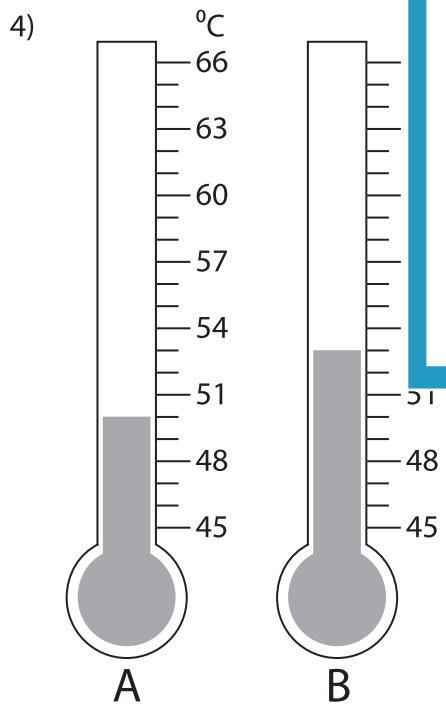
- B reads a lower temperature than A
- A reads a lower temperature than B



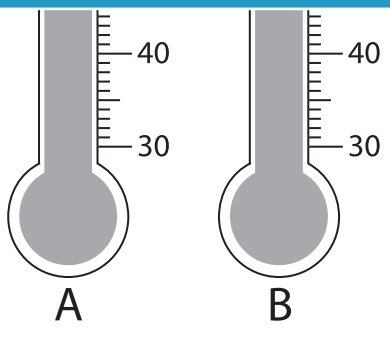
- B reads a lower temperature than A
- A reads a lower temperature than B




- B reads a higher temperature than A
- A reads a higher temperature than B



- B reads a lower temperature than A
- A reads a lower temperature than B



- A reads a higher temperature than B
- B reads a higher temperature than A



- A reads a lower temperature than B
- A reads a higher temperature than B

PREVIEW

Gain complete access to the largest collection of worksheets in all subjects!

Members, please log in to download this worksheet.

Not a member? Please sign up to gain complete access.

www.mathworksheets4kids.com