Name :_____ Score :_____

Measuring Bars

Quarter inches: S3

Measure the length of each bar.

1) 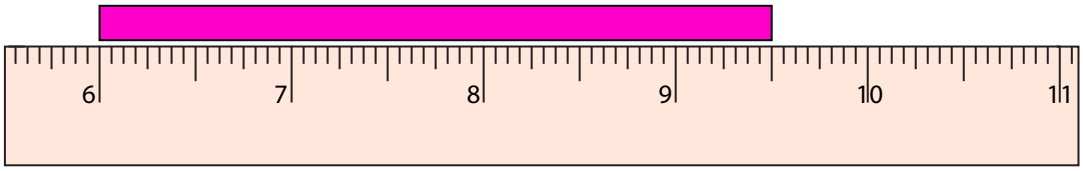

_____ in

2) 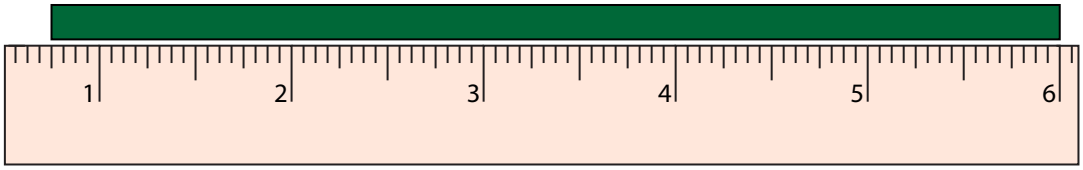

_____ in

3) 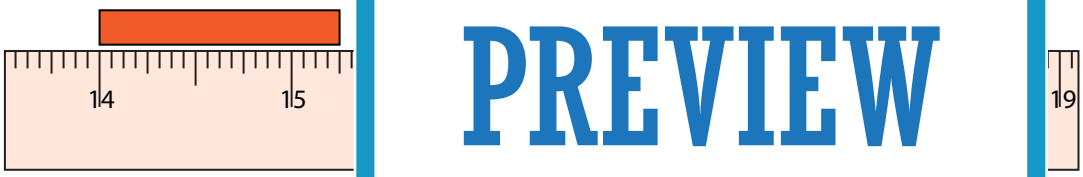

_____ in

4) 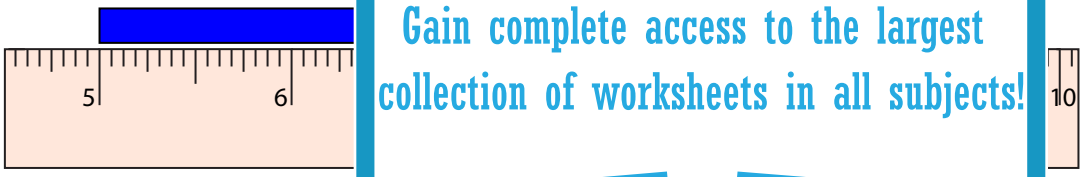

_____ in

5) 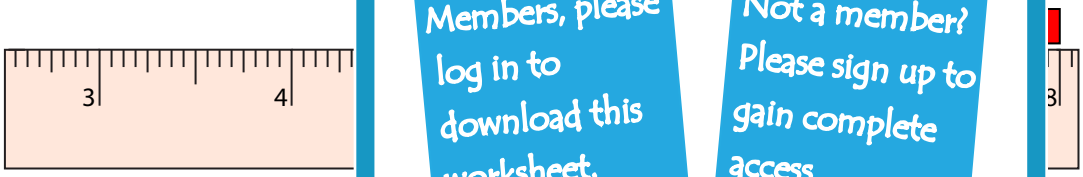

_____ in

6) 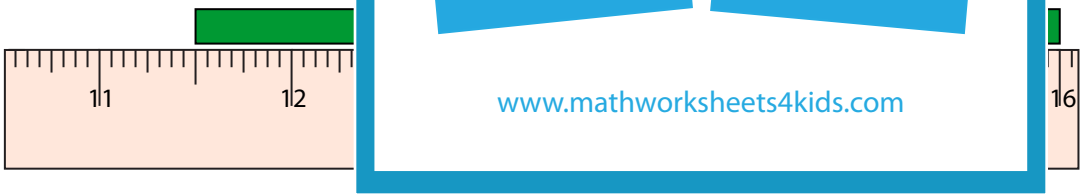

_____ in

7) 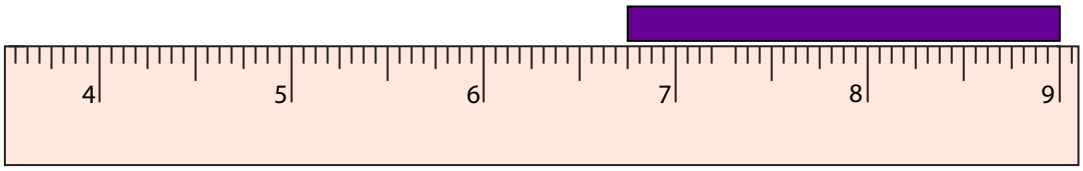

_____ in

8) 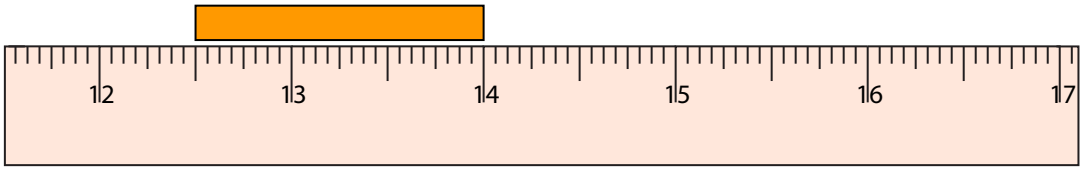

_____ in

PREVIEW

Gain complete access to the largest collection of worksheets in all subjects!

Members, please log in to download this worksheet.

Not a member? Please sign up to gain complete access.

www.mathworksheets4kids.com

Name :_____ Score :_____

Answer key

Measuring Bars

Quarter inches: S3

Measure the length of each bar.

1) 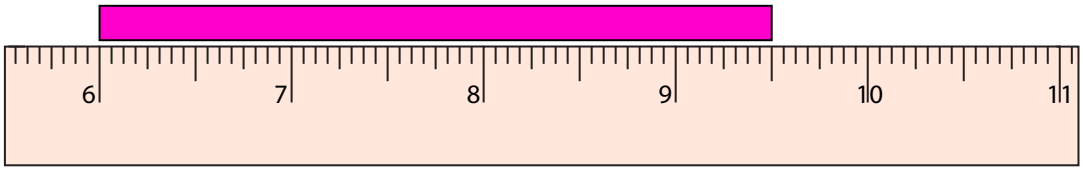

$3\frac{1}{2}$ in

2) 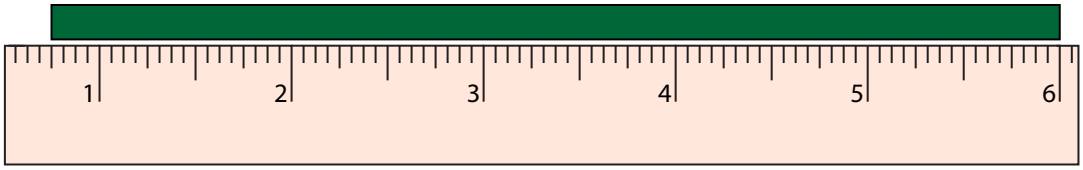

$5\frac{1}{4}$ in

3) 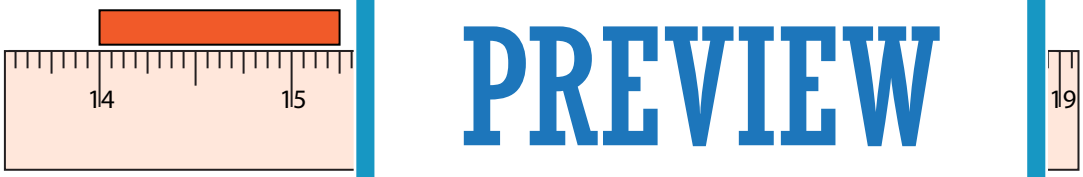

$1\frac{1}{4}$ in

4) 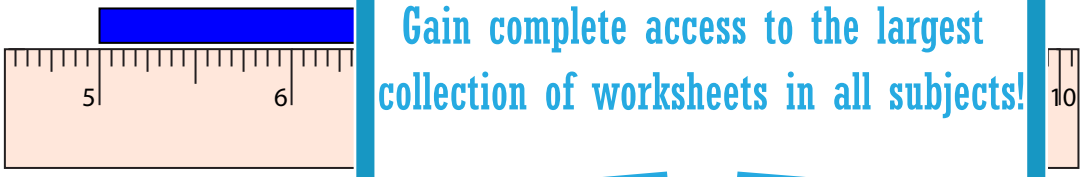

$4\frac{3}{4}$ in

5) 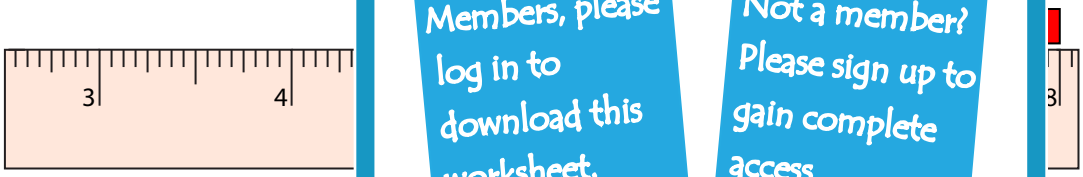

$3\frac{1}{4}$ in

6) 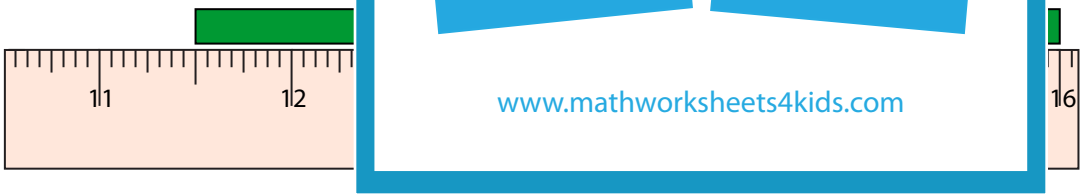

$4\frac{1}{2}$ in

7) 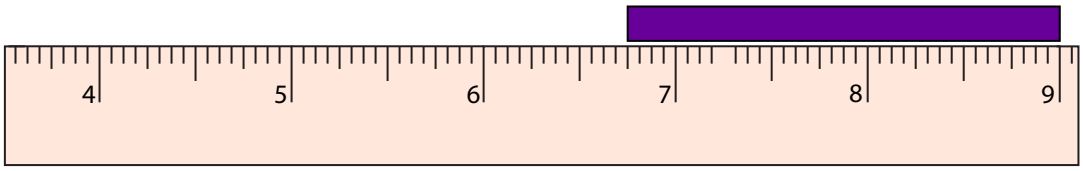

$2\frac{1}{4}$ in

8) 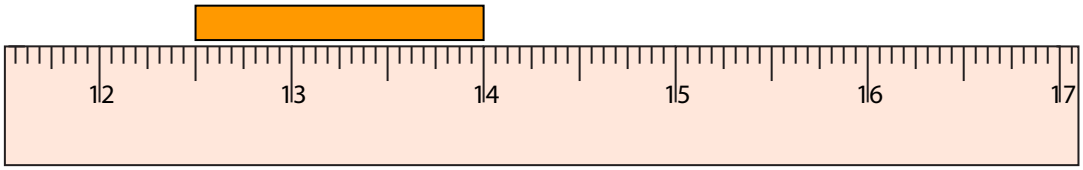

$1\frac{1}{2}$ in

PREVIEW

Gain complete access to the largest collection of worksheets in all subjects!

Members, please log in to download this worksheet.

Not a member? Please sign up to gain complete access.

www.mathworksheets4kids.com