Name :_____ Score :_____

Measuring Bars

Whole Centimeter: S3

Measure the length of each bar.

1) 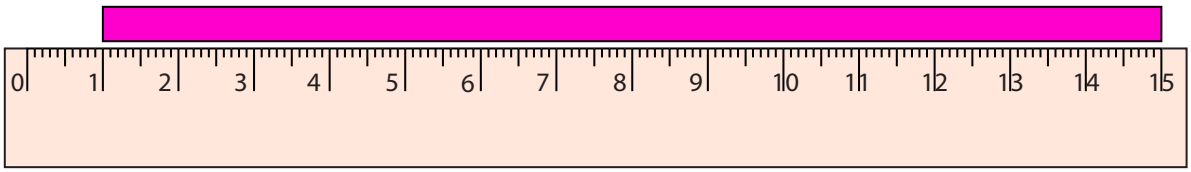

_____ cm

2) 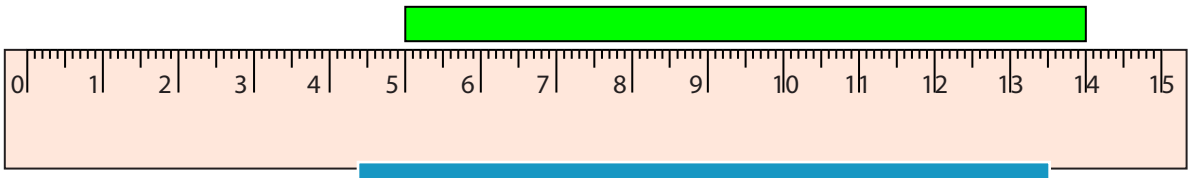

_____ cm

3) 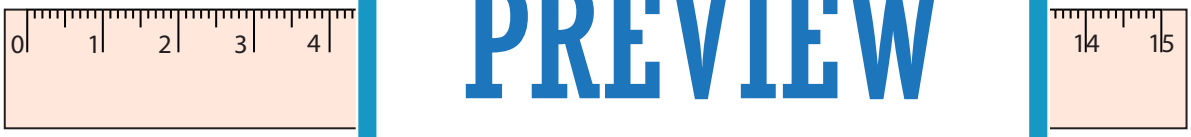

_____ cm

4) 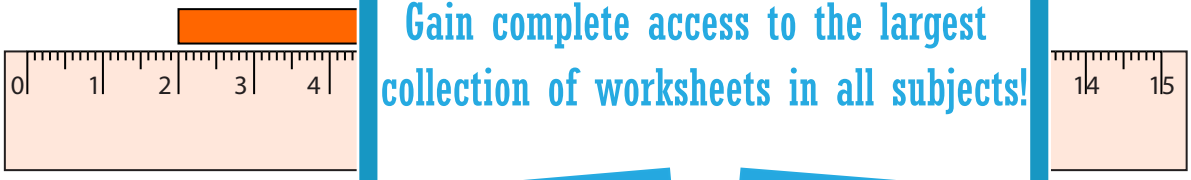

_____ cm

5) 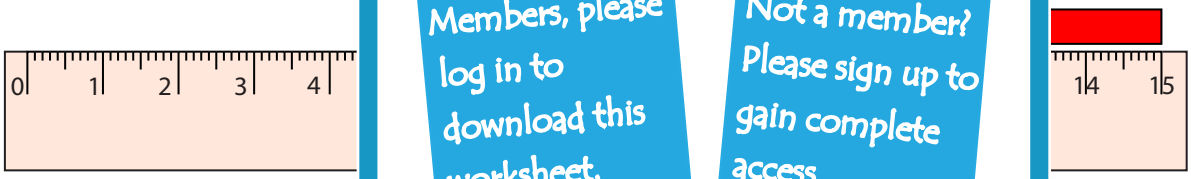

_____ cm

6) 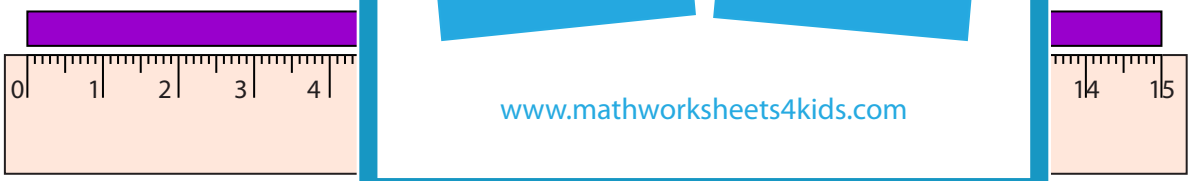

_____ cm

7) 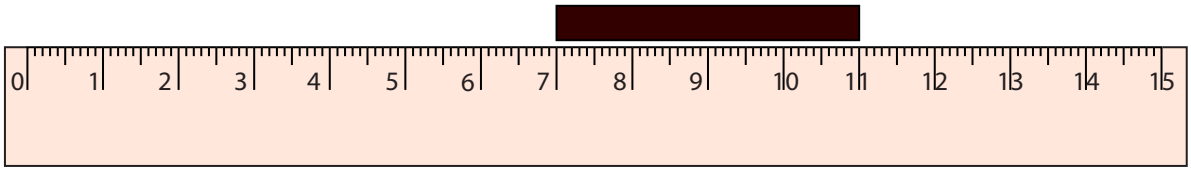

_____ cm

8) 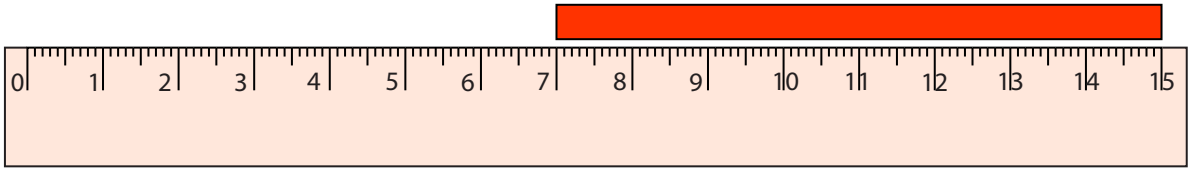

_____ cm

PREVIEW

Gain complete access to the largest collection of worksheets in all subjects!

Members, please log in to download this worksheet.

Not a member? Please sign up to gain complete access.

www.mathworksheets4kids.com

Name :_____ Score :_____

Answer key

Measuring Bars

Whole Centimeter: S3

Measure the length of each bar.

1) 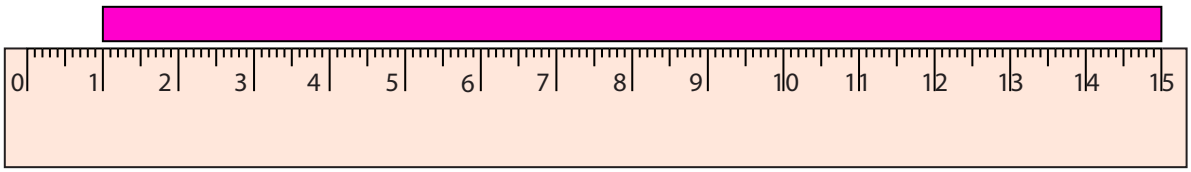

14 cm

2) 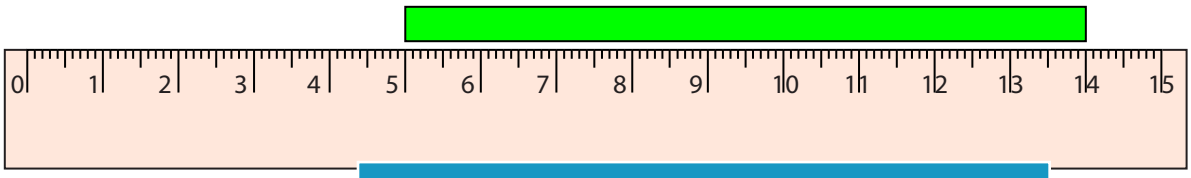

9 cm

3) 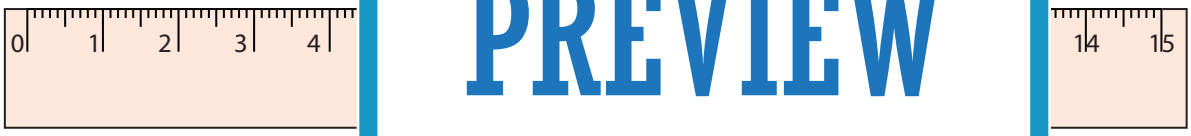

6 cm

4) 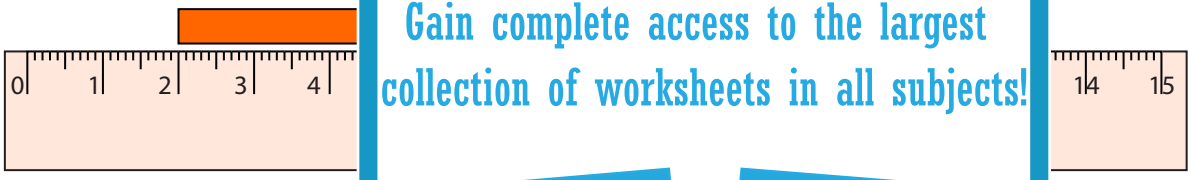

3 cm

5) 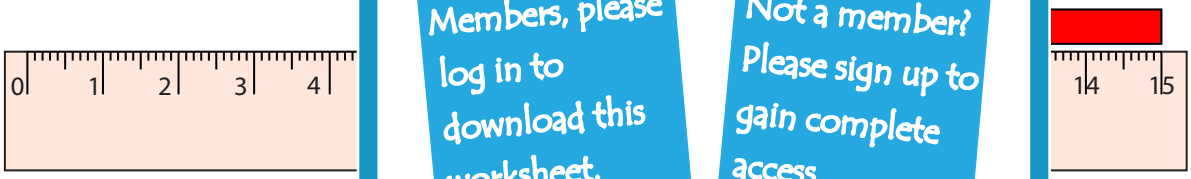

5 cm

6) 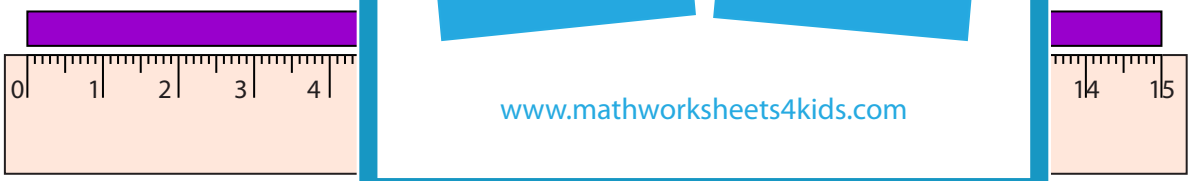

15 cm

7) 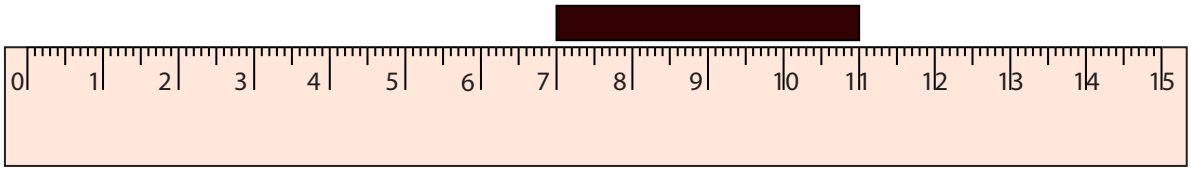

4 cm

8) 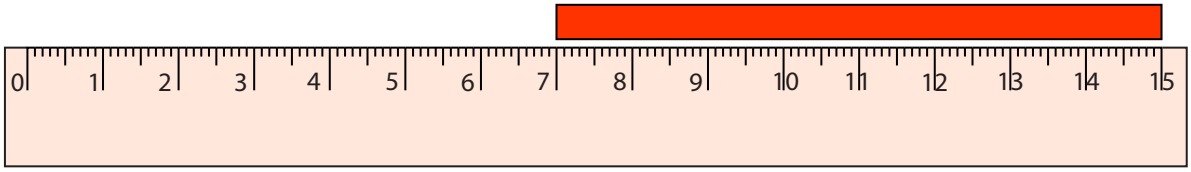

8 cm

PREVIEW

Gain complete access to the largest collection of worksheets in all subjects!

Members, please log in to download this worksheet.

Not a member? Please sign up to gain complete access.

www.mathworksheets4kids.com