Name : _____ Score : _____

Measuring Objects - Blocks

Sheet 2

Measure each object using blocks.

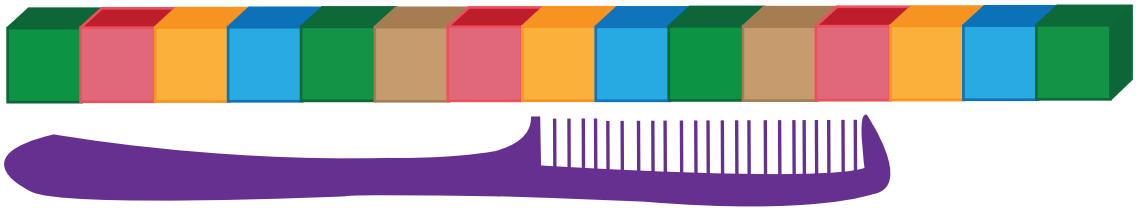

blocks

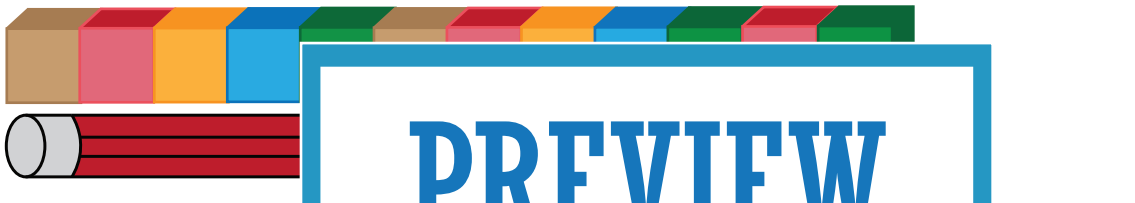

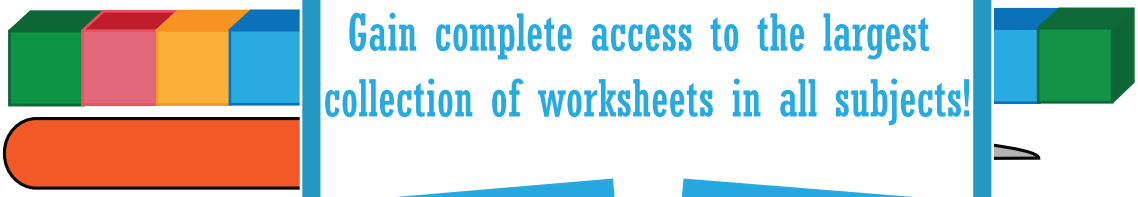

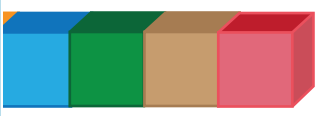

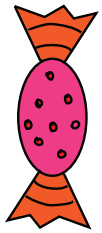

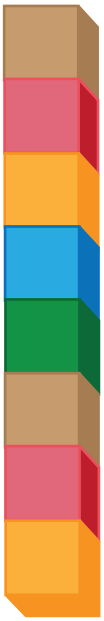

ocks

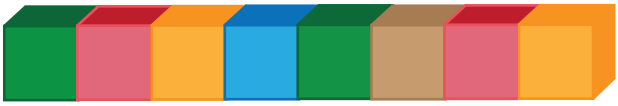

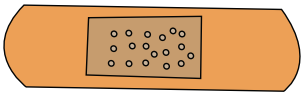

blocks

blocks

PREVIEW

Gain complete access to the largest collection of worksheets in all subjects!

Members, please log in to download this worksheet.

Not a member? Please sign up to gain complete access.

www.mathworksheets4kids.com

Name : _____ **Answer Key** Score : _____

Measuring Objects - Blocks

Sheet 2

Measure each object using blocks.

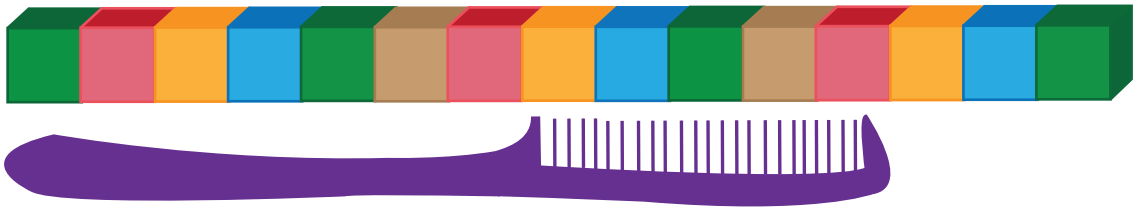

12 blocks

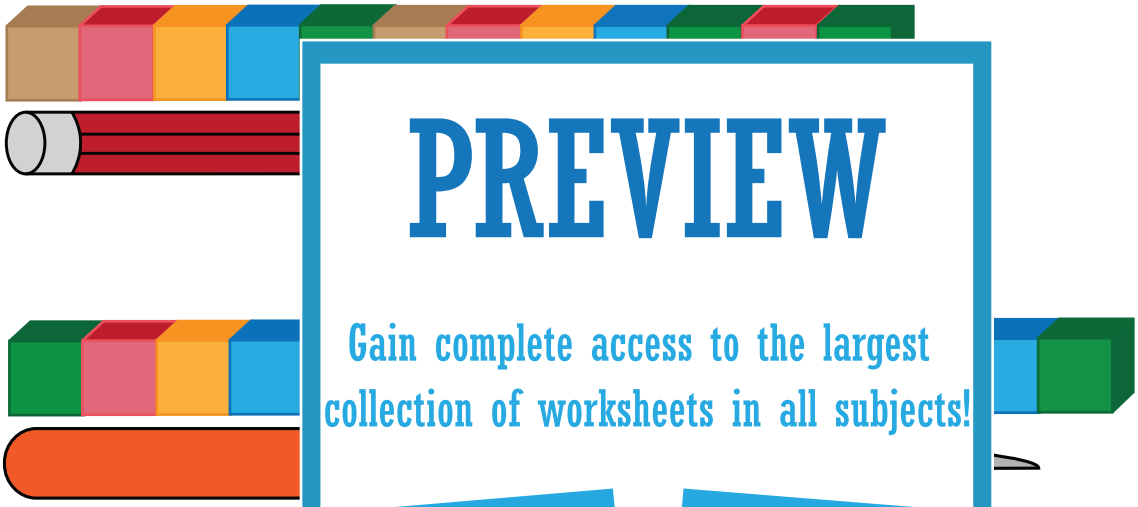

14

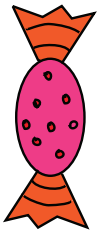

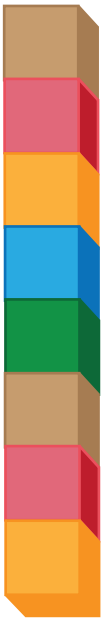

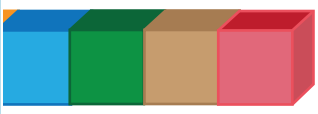

ocks

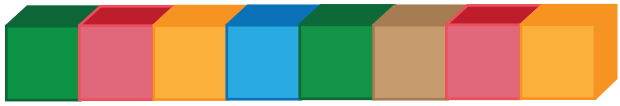

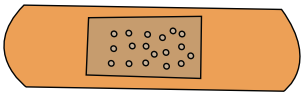

3 blocks

4 blocks

PREVIEW

Gain complete access to the largest collection of worksheets in all subjects!

Members, please log in to download this worksheet.

Not a member? Please sign up to gain complete access.

www.mathworksheets4kids.com