Name : _____ Score : _____

Sheet 3

Estimating Linear Measurement

Choose the correct answer that best estimates length, height or depth of each object.

1)

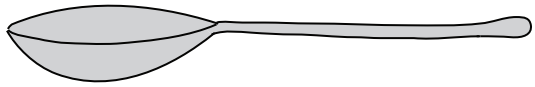

Length of spoon

- 5 feet
- 2 yards
- 5 inches

2)

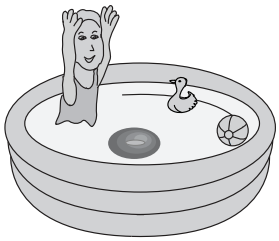

Depth of bathtub

- 3 yards
- 8 inches
- 2 feet

3)

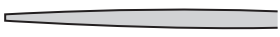

Length of brush

- 3 feet
- 10 i

er

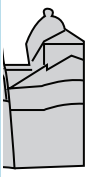

nches
- 20 feet

5)

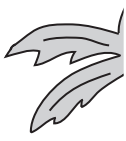

Height of tree

- 9 inches
- 3 fe

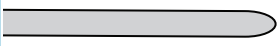

ches
- 5 yards

7)

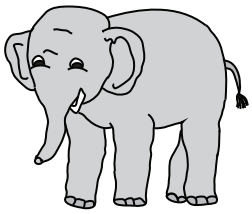

Height of baby elephant

- 5 yards
- 5 feet
- 5 inches

8)

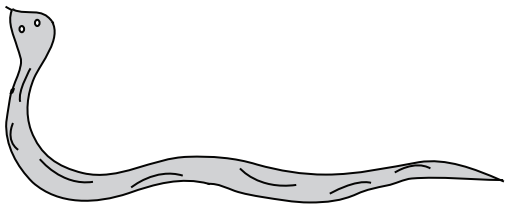

Length of snake

- 6 feet
- 4 inches
- 10 yards

PREVIEW

Gain complete access to the largest collection of worksheets in all subjects!

Members, please log in to download this worksheet.

Not a member? Please sign up to gain complete access.

www.mathworksheets4kids.com

Name : _____ Score : _____

Answer Key

Estimating Linear Measurement

Sheet 3

Choose the correct answer that best estimates length, height or depth of each object.

1)

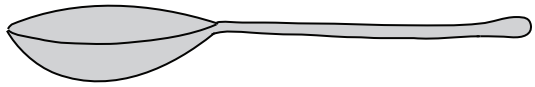

Length of spoon

- 5 feet
- 2 yards
- **5 inches**

2)

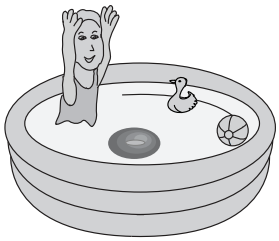

Depth of bathtub

- 3 yards
- 8 inches
- **2 feet**

3)

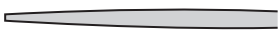

Length of brush

- 3 feet
- **10 i**

er

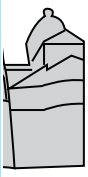

nches
- 20 feet

5)

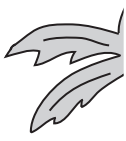

Height of tree

- 9 inches
- 3 fe

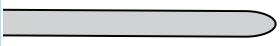

ches
- 5 yards

7)

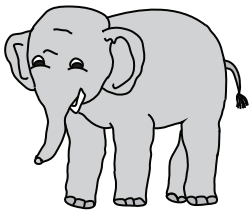

Height of baby elephant

- 5 yards
- **5 feet**
- 5 inches

8)

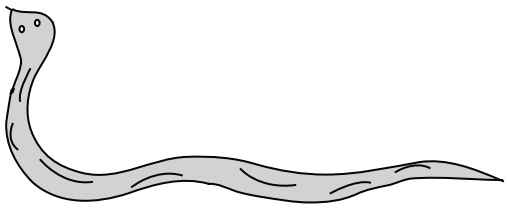

Length of snake

- **6 feet**
- 4 inches
- 10 yards

PREVIEW

Gain complete access to the largest collection of worksheets in all subjects!

Members, please log in to download this worksheet.

Not a member? Please sign up to gain complete access.

www.mathworksheets4kids.com