Name :_____ Score :_____

Reading Tapes

Feet and Inches: S2

Example:

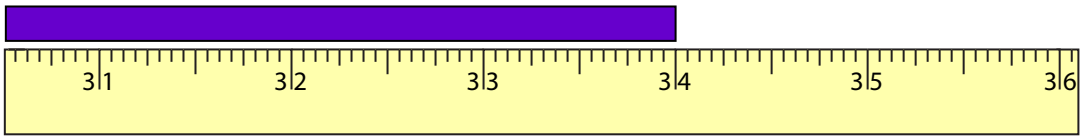

__2__ feet __10__ inches

Length = 34 inches

1 feet = 12 inches

There are 2 feet 10 inches in 34 inches

2 - feet

12 | 34
24
10 - inches

Measure the length of e

1)

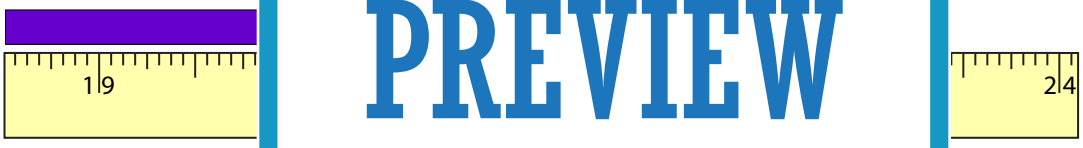

_____ feet _

2)

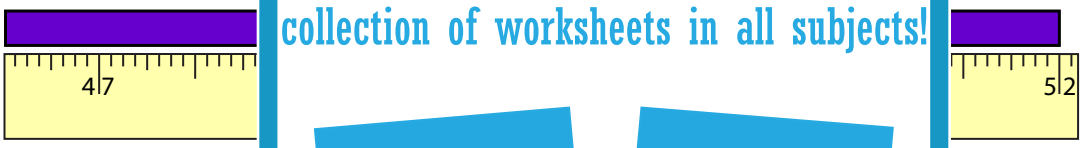

_____ feet _

3)

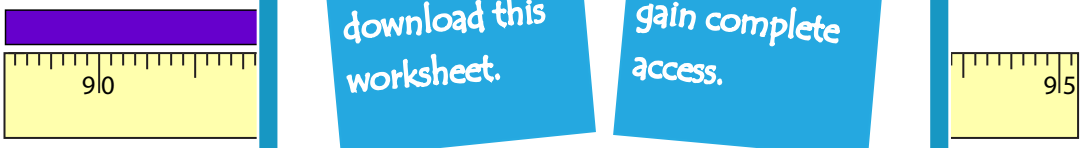

_____ feet _

4)

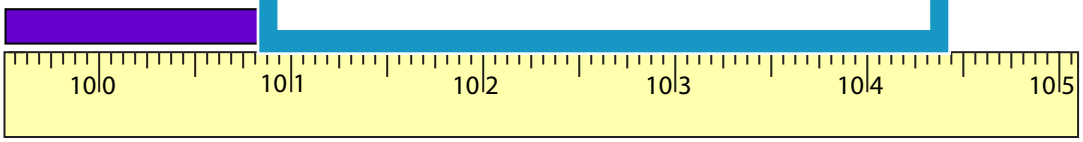

_____ feet _____ inches

5)

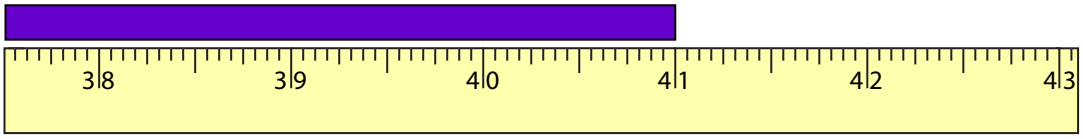

_____ feet _____ inches

PREVIEW

Gain complete access to the largest collection of worksheets in all subjects!

Members, please log in to download this worksheet.

Not a member? Please sign up to gain complete access.

www.mathworksheets4kids.com

Name :_____ Score :_____

Answer key

Reading Tapes

Feet and Inches: S2

Example:

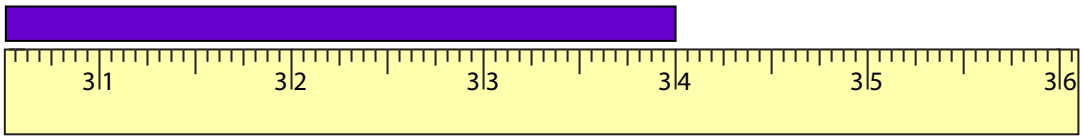

__2__ feet __10__ inches

Length = 34 inches

1 feet = 12 inches

There are 2 feet 10 inches in 34 inches

```
      2 - feet
12 | 34
   | 24
   | 10 - inches
```

Measure the length of e

1)

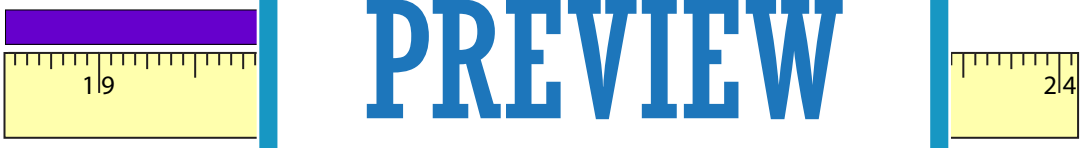

__1__ feet _

2)

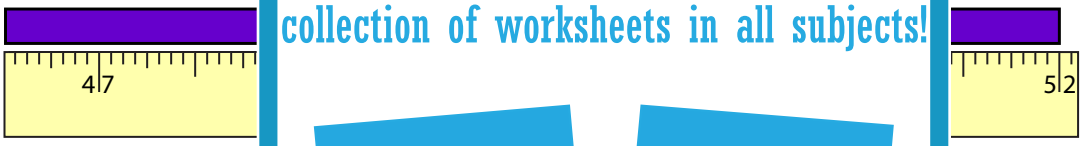

__4__ feet _

3)

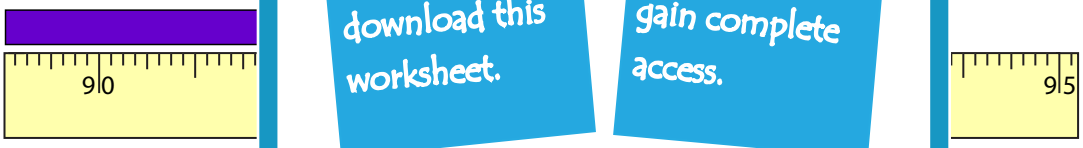

__7__ feet _

4)

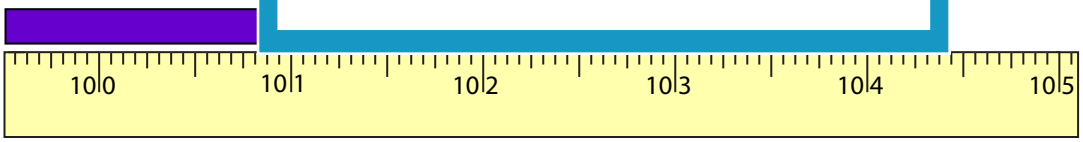

__8__ feet __8__ inches

5)

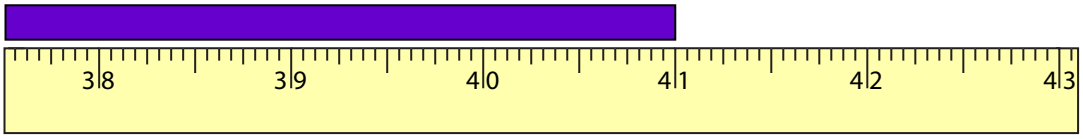

__3__ feet __5__ inches

PREVIEW

Gain complete access to the largest collection of worksheets in all subjects!

Members, please log in to download this worksheet.

Not a member? Please sign up to gain complete access.

www.mathworksheets4kids.com