Name :_____ Score :_____

Reading Tapes

Feet and Inches: S3

Example:

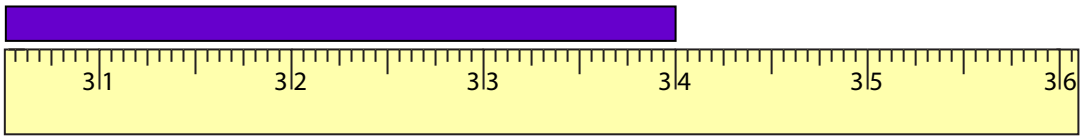

2 feet 10 inches

Length = 34 inches

1 feet = 12 inches

There are 2 feet 10 inches in 34 inches

2 - feet

12 | 34
24
10 - inches

Measure the length of e

1)

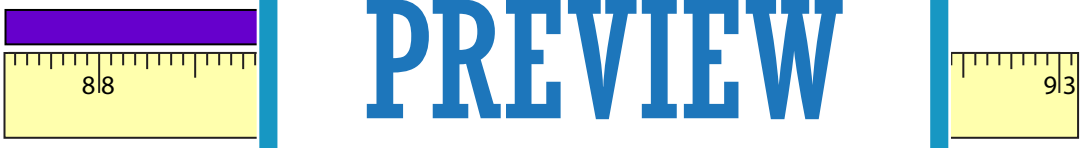

_____feet _

2)

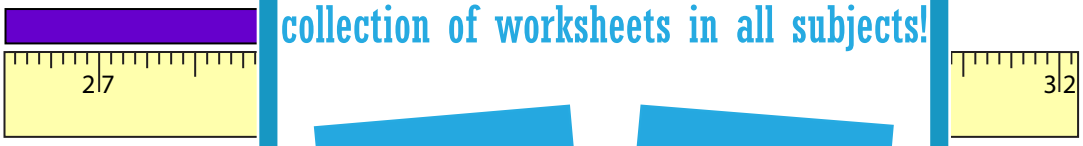

_____feet _

3)

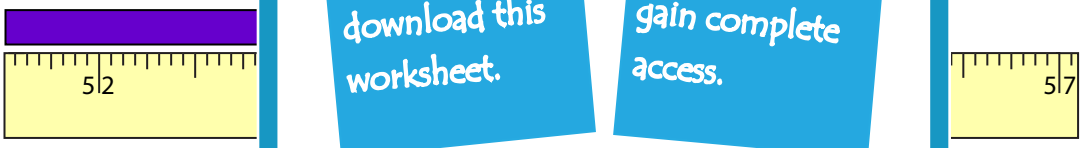

_____feet _

4)

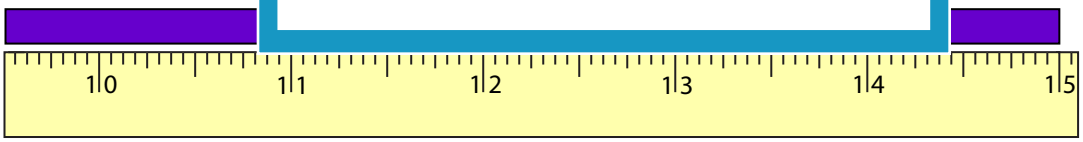

_____feet _____inches

5)

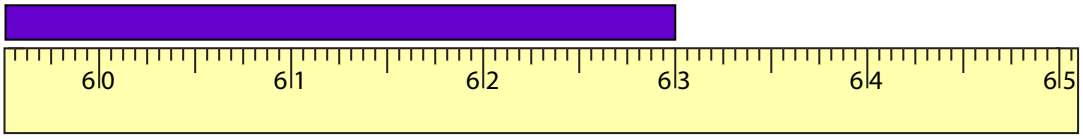

_____feet _____inches

PREVIEW

Gain complete access to the largest collection of worksheets in all subjects!

Members, please log in to download this worksheet.

Not a member? Please sign up to gain complete access.

www.mathworksheets4kids.com

Name :_____ Score :_____

Answer key

Reading Tapes

Feet and Inches: S3

Example:

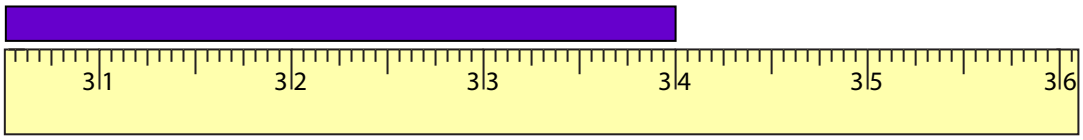

2 feet 10 inches

Length = 34 inches

1 feet = 12 inches

There are 2 feet 10 inches in 34 inches

2 - feet

12 | 34
24
10 - inches

Measure the length of e

1)

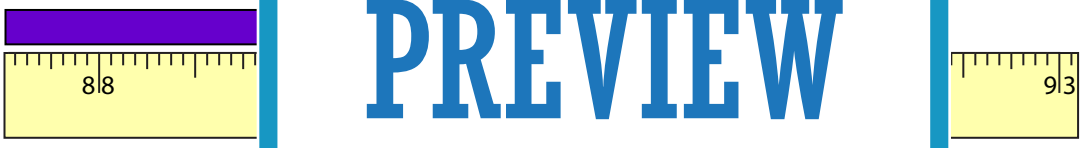

7 feet

2)

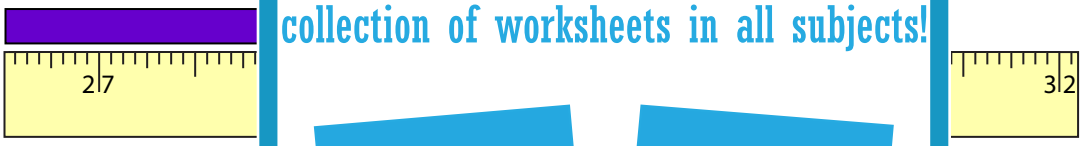

2 feet

3)

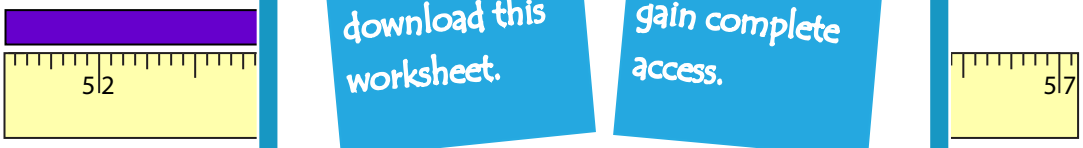

4 feet

4)

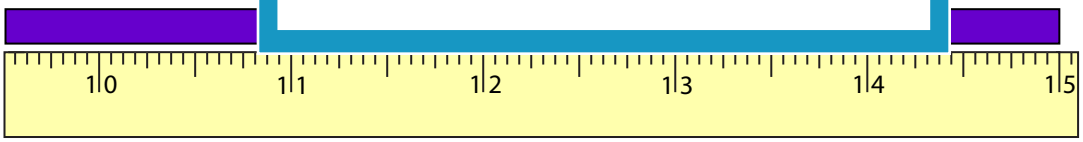

1 feet 3 inches

5)

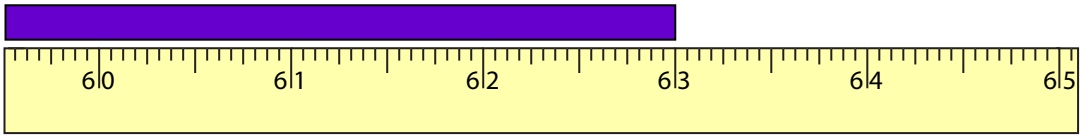

5 feet 3 inches

PREVIEW

Gain complete access to the largest collection of worksheets in all subjects!

Members, please log in to download this worksheet.

Not a member? Please sign up to gain complete access.

www.mathworksheets4kids.com