Name : _____

More vs Less

Sheet 2

1)

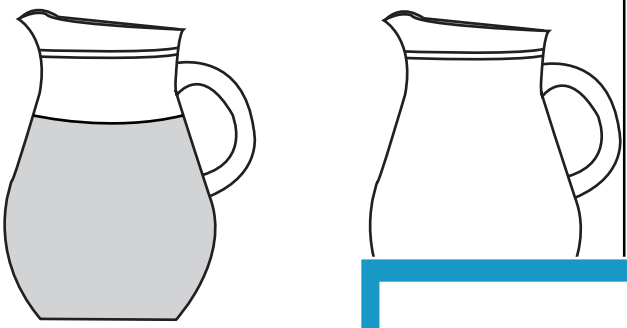

Shade B to show the liquid less than A.

A

2)

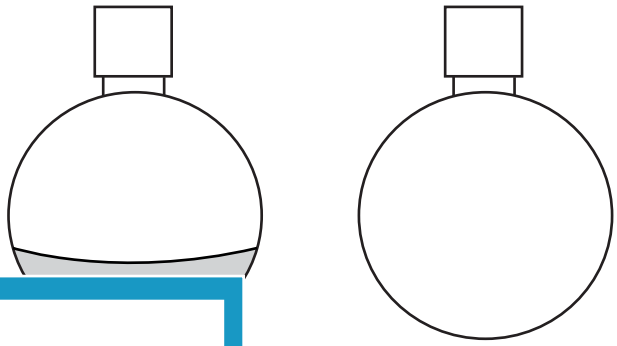

Shade B to show the liquid more than A.

B

3)

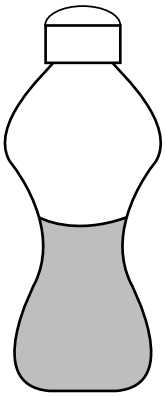

Shade B to show the liq

A

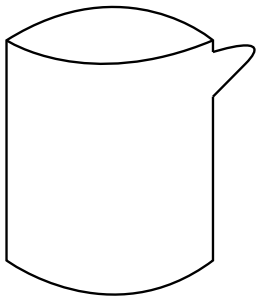

w the liquid less than A.

B

5)

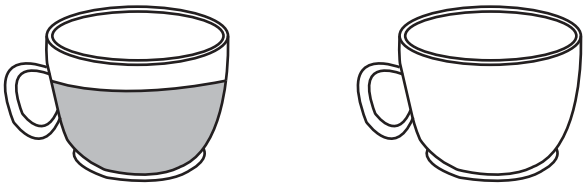

Shade B to show the liq

A B

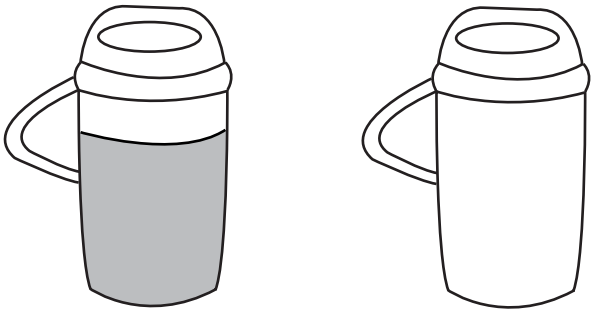

w the liquid less than A.

A B

PREVIEW

Gain complete access to the largest collection of worksheets in all subjects!

Members, please log in to download this worksheet.

Not a member? Please sign up to gain complete access.

www.mathworksheets4kids.com