Name : _____

More vs Less

Sheet 3

1)

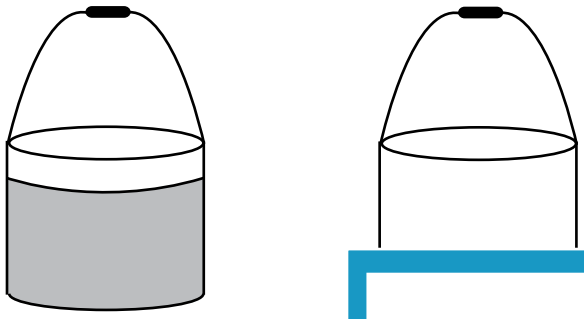

Shade B to show the liquid less than A.

A

2)

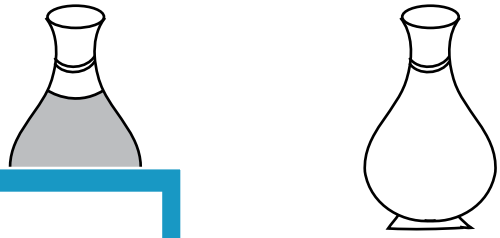

Shade B to show the liquid less than A.

B

3)

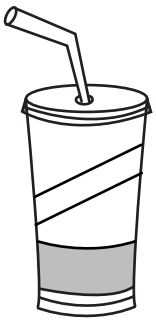

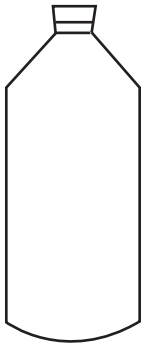

Shade B to show the lic

A

ow the liquid less than A.

B

5)

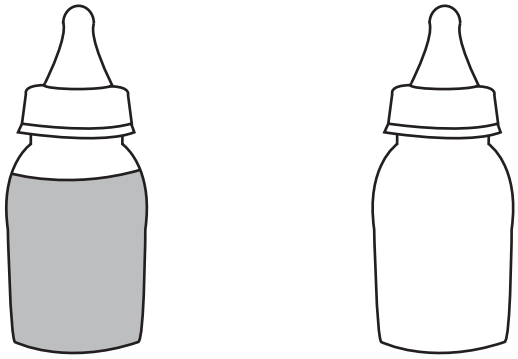

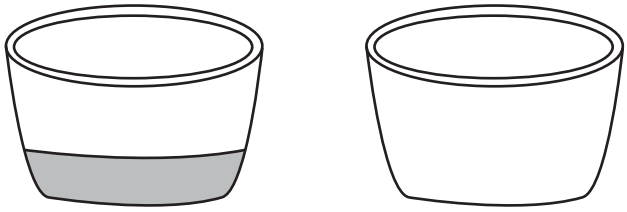

Shade B to show the li

A B

w the liquid more than A.

A B

PREVIEW

Gain complete access to the largest collection of worksheets in all subjects!

Members, please log in to download this worksheet.

Not a member? Please sign up to gain complete access.

www.mathworksheets4kids.com