Name : _____

L2S4

Completing Multiplication Equations

Complete the multiplication equation that describes each array.

1)

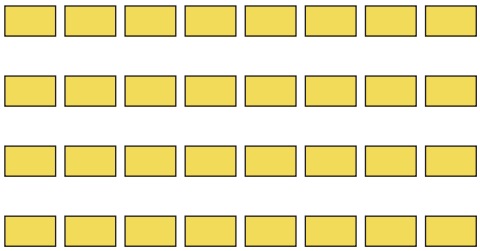

$\square \times 8$

2)

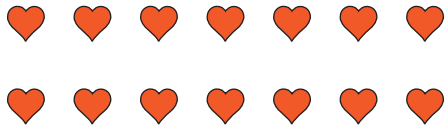

$7 = 14$

3)

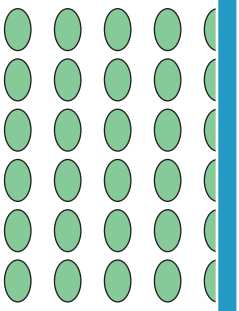

$6 \times \square$

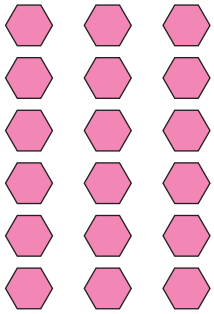

$\square = 30$

5)

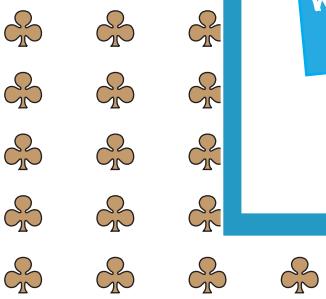

$\square \times 4 = 20$

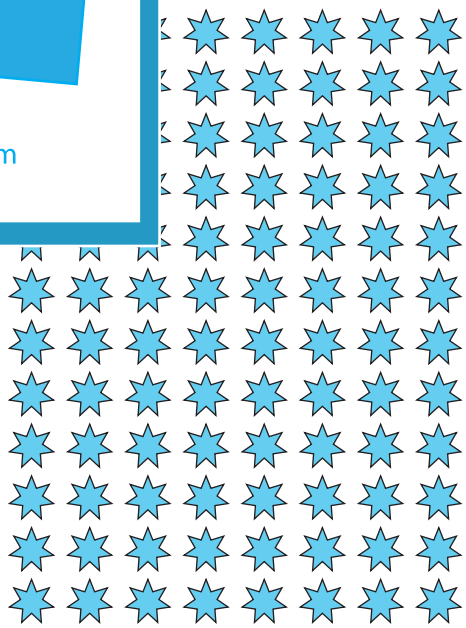

$\square \times 8 = 96$

7)

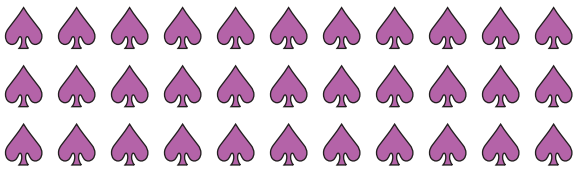

$3 \times \square = 33$

PREVIEW

Gain complete access to the largest collection of worksheets in all subjects!

Members, please log in to download this worksheet.

Not a member? Please sign up to gain complete access.

www.mathworksheets4kids.com