Name : _____

L1S1

# Multiplication Sentence: Arrays

Write a multiplication sentence that describes each array.

1)

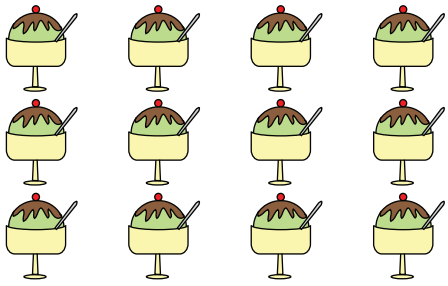

_____ × _____ = _____

2)

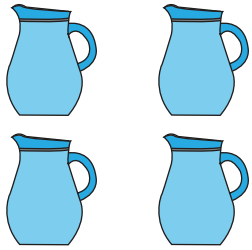

_____ × _____ = _____

3)

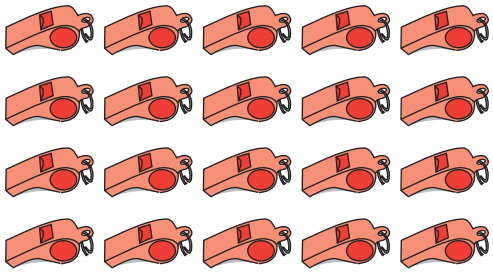

_____ × _____ = _____

4)

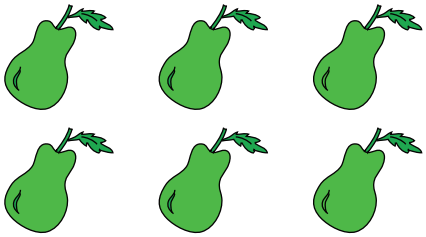

_____ × _____ = _____

5)

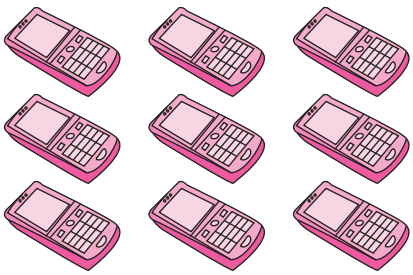

_____ × _____ = _____

6)

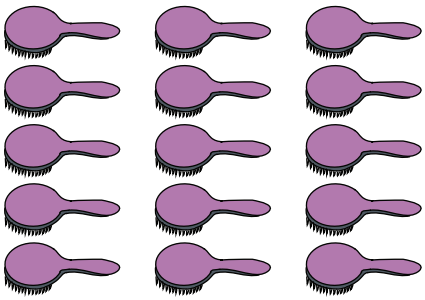

_____ × _____ = _____

7)

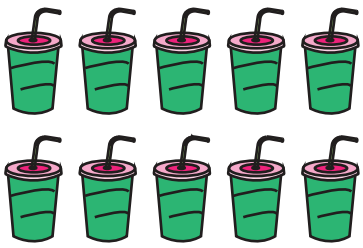

_____ × _____ = _____

8)

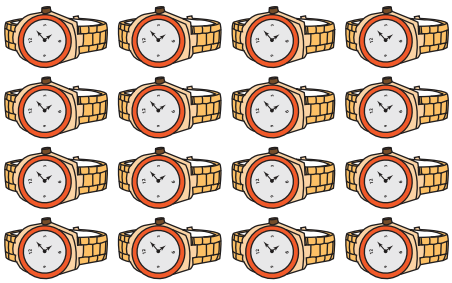

_____ × _____ = _____