Name : _____

# One More or One Less

Sheet 1

Count the number of pictures, and write the number that is one more and the number that is one less.

1)

| 1 Less | 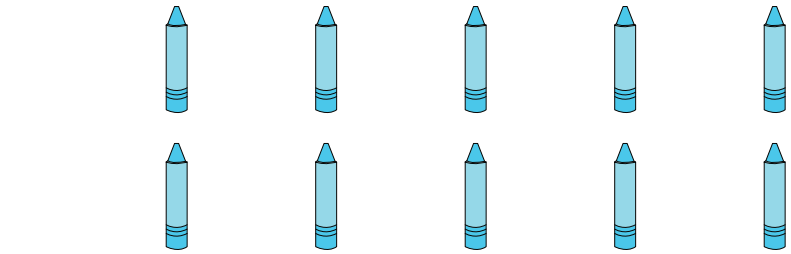 | 1 More |
|---|---|---|

2)

| 1 Less | 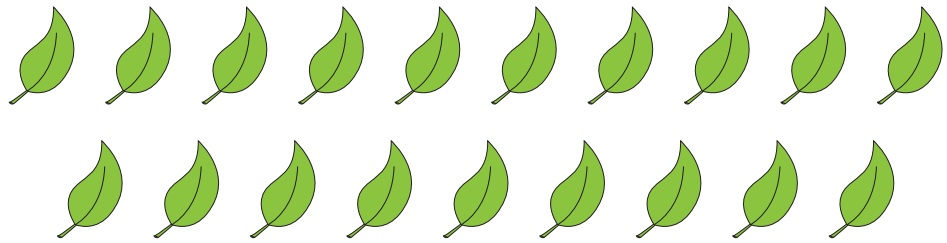 | 1 More |
|---|---|---|

3)

| 1 Less | 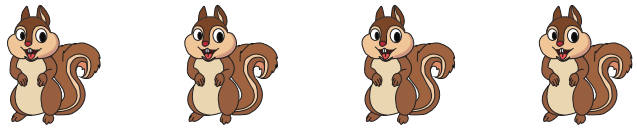 | 1 More |
|---|---|---|

4)

| 1 Less | 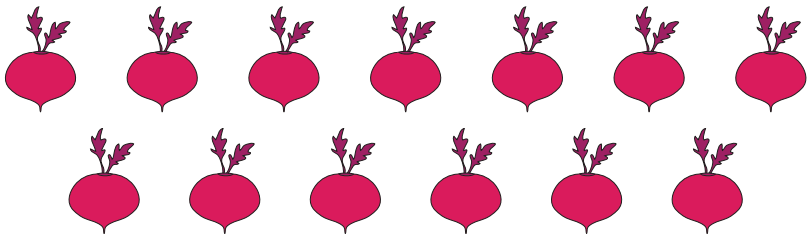 | 1 More |
|---|---|---|

5)

| 1 Less | 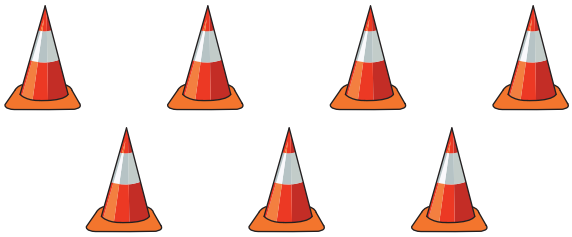 | 1 More |
|---|---|---|