Name : _____

Drawing Shapes

Sheet 1

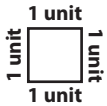

Draw any shape in each grid with the following perimeter.

1) Perimeter = 16 units

2) Perimeter = 10 units

3) Perimeter =18 units

4) Perimeter = 14 uni

Perimeter = 6 units

7) Perimeter = 8 units

Perimeter = 22 units

PREVIEW

Gain complete access to the largest collection of worksheets in all subjects!

Members, please log in to download this worksheet.

Not a member? Please sign up to gain complete access.

www.mathworksheets4kids.com

Draw three different shapes with the perimeter 14 units.

10)

11)

12)